Name:_____ Date: _____

Addition

Add the numbers that are signed below and write the answer in the answer box.

Question **Answer**

1. 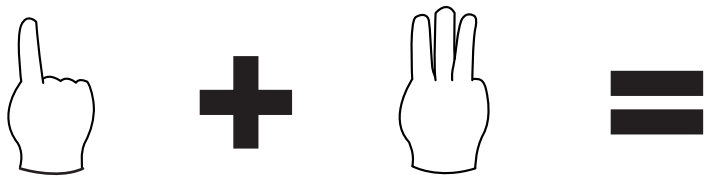 _____

2. 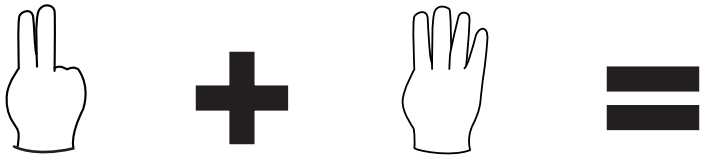 _____

3. 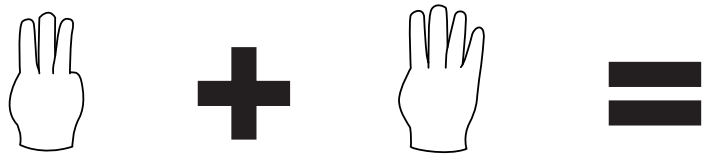 _____

4. 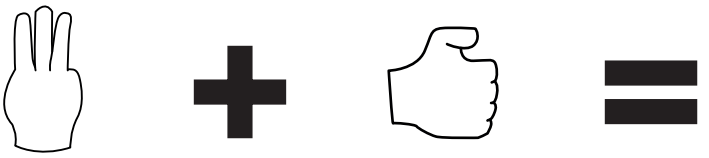 _____

5. 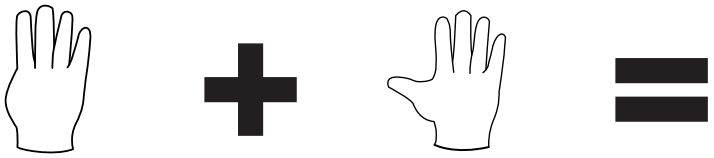 _____

6. 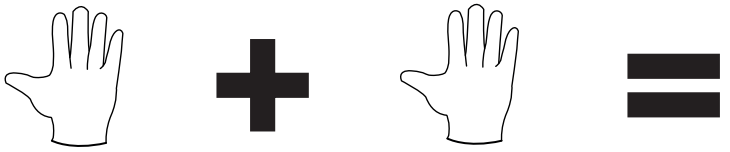 _____

7. 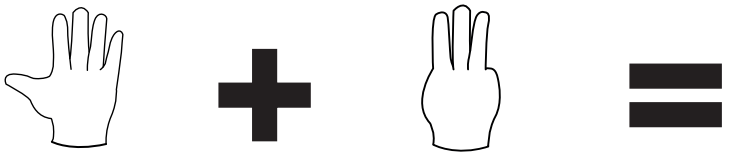 _____

Copyright © 2012 Seen to be Heard™ (UK) Ltd. www.primarysign.com

Name:_____ Date: _____

Addition

Add the numbers that are signed below and write the answer in the answer box.

Question **Answer**

1. 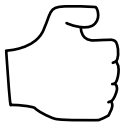 + 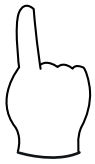 =

2. 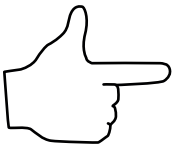 + 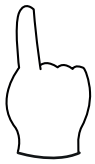 =

3. 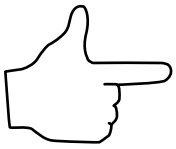 + 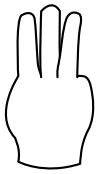 =

4. 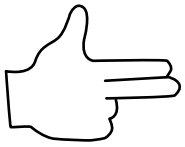 + 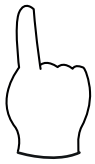 =

5. 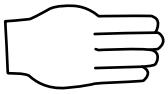 + 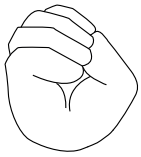 =

6. 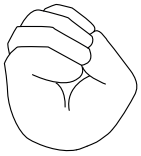 + 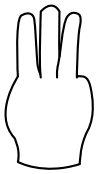 =

7. 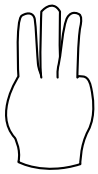 + 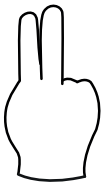 =

Copyright © 2012 Seen to be Heard™ (UK) Ltd. www.primarysign.com

Name:_____ Date: _____

Addition

Add the numbers that are signed below and write the answer in the answer box.

Question | Answer

1. 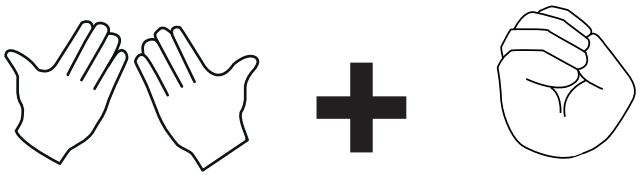 = ☐

2. 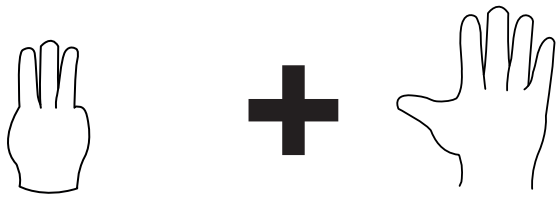 = ☐

3. 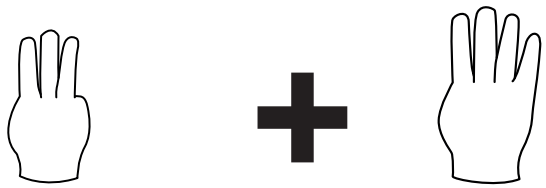 = ☐

4. 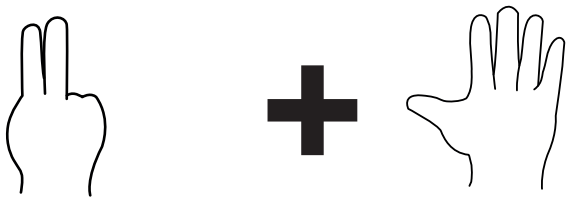 = ☐

5. 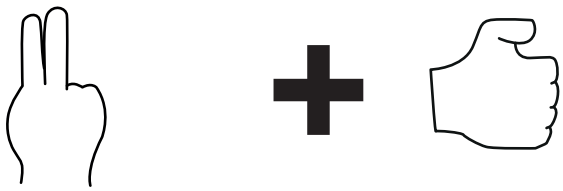 = ☐

6. 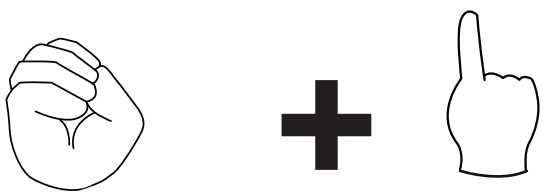 = ☐

7. 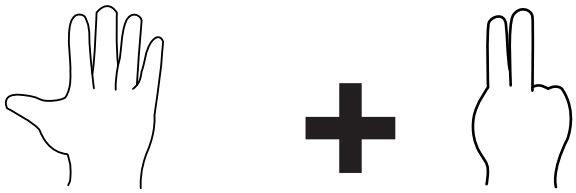 = ☐

Copyright © 2012 Seen to be Heard™ (UK) Ltd. www.primarysign.com

Name:_____ Date: _____

Addition

Add the numbers that are signed below and write the answer in the answer box.

Question **Answer**

1. 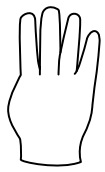 + 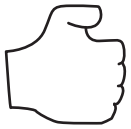 = ☐

2. 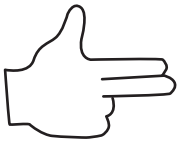 + 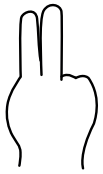 = ☐

3. 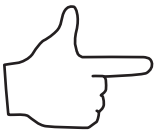 + 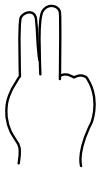 = ☐

4. 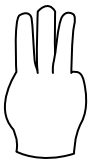 + 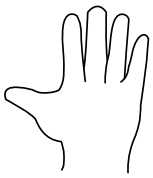 = ☐

5. 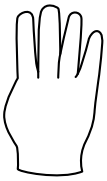 + 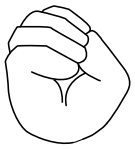 = ☐

6. 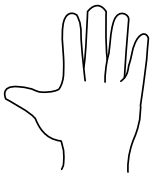 + 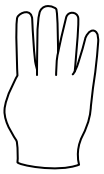 = ☐

7. 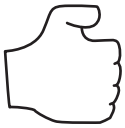 + 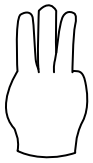 = ☐

Copyright © 2012 Seen to be Heard™ (UK) Ltd. www.primarysign.com

Name:_____ Date: _____

Addition

Add the numbers that are signed below and write the answer in the answer box.

Question **Answer**

1. 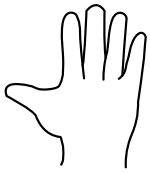 + 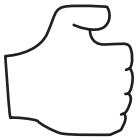 =

2. 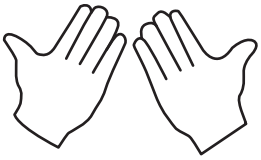 + 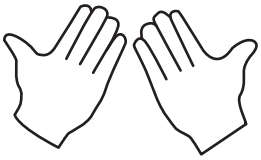 =

3. 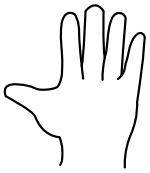 + 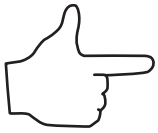 =

4. 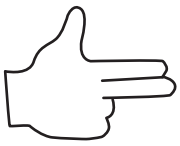 + 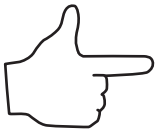 =

5. 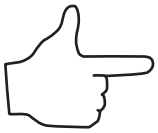 + 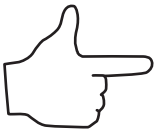 =

6. 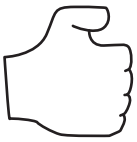 + 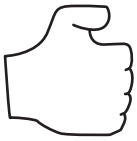 =

7. 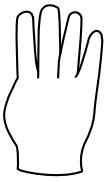 + 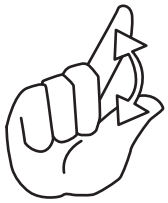 =

Copyright © 2012 Seen to be Heard™ (UK) Ltd. www.primarysign.com

Name:_____ Date: _____

Addition

Add the numbers that are signed below and write the answer in the answer box.

Question **Answer**

1. 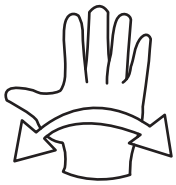 + 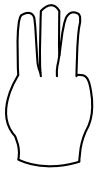 =

2. 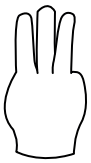 + 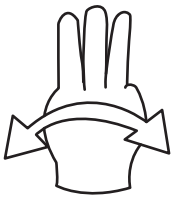 =

3. 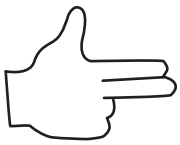 + 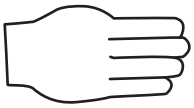 =

4. 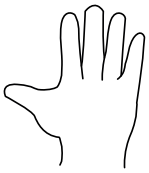 + 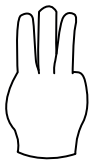 =

5. 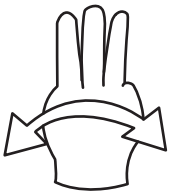 + 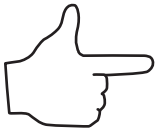 =

6. 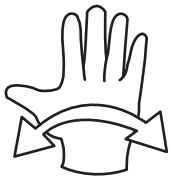 + 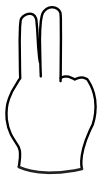 =

7. 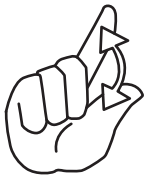 + 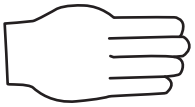 =

Copyright © 2012 Seen to be Heard™ (UK) Ltd. www.primarysign.com

Name:_____ Date: _____

Addition

Add the numbers that are signed below and write the answer in the answer box.

Question **Answer**

1. 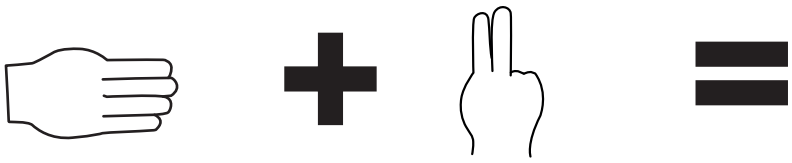

2. 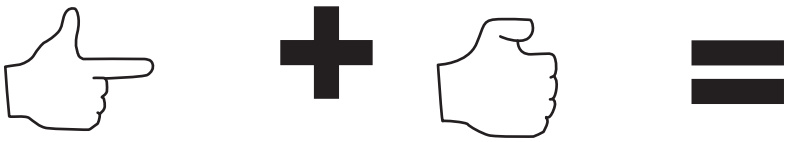

3. 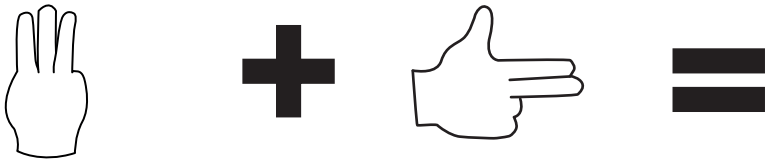

4. 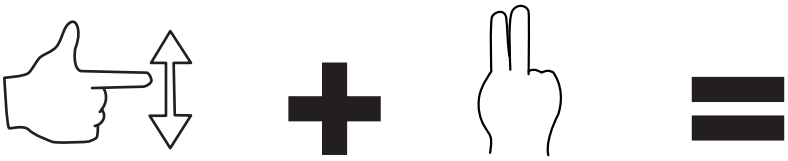

5. 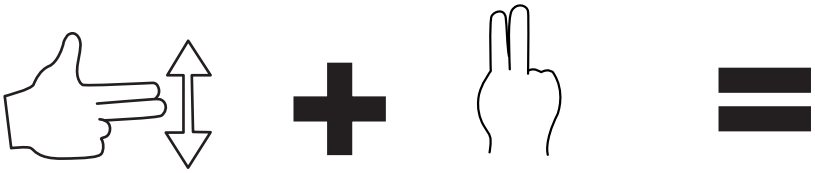

6. 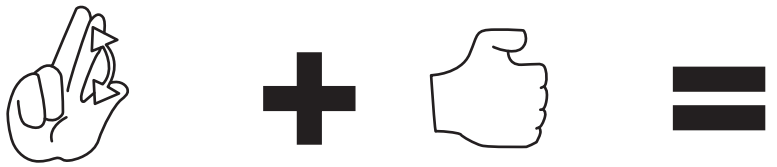

7. 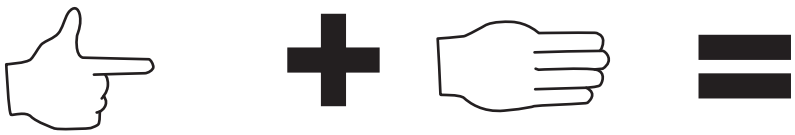

Copyright © 2012 Seen to be Heard™ (UK) Ltd. www.primarysign.com

Name:_____ Date: _____

Addition

Add the numbers that are signed below and write the answer in the answer box.

Question **Answer**

1. 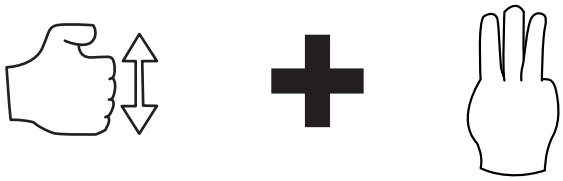 = ☐

2. 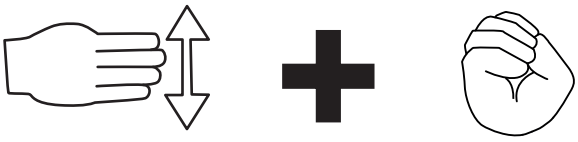 = ☐

3. 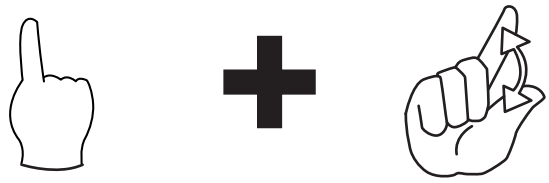 = ☐

4. 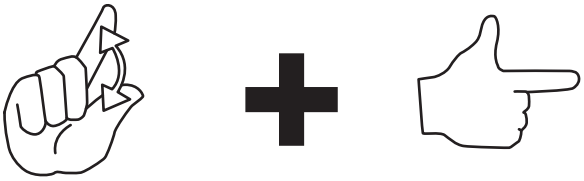 = ☐

5. 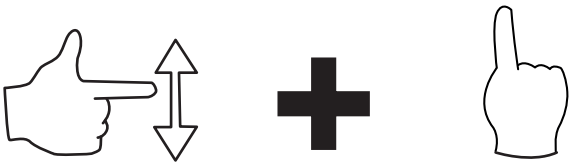 = ☐

6. 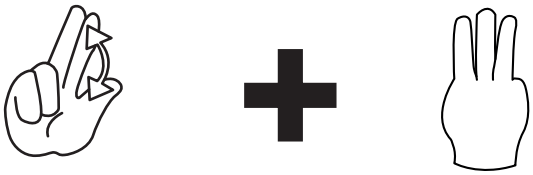 = ☐

7. 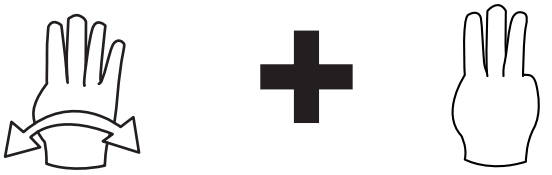 = ☐

Copyright © 2012 Seen to be Heard™ (UK) Ltd. www.primarysign.com