Name:_____ Date: _____

Addition

Add the numbers that are signed below and write the answer in the answer box.

Question						Answer
1.	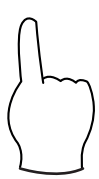	+	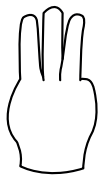	=		4
2.	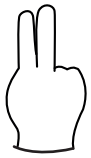	+	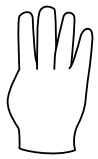	=		6
3.	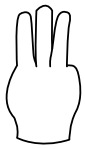	+	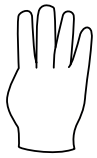	=		7
4.	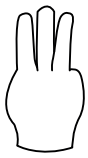	+	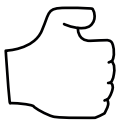	=		9
5.	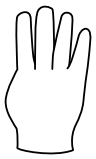	+	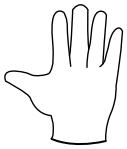	=		9
6.	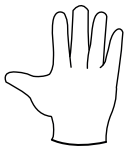	+	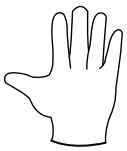	=		10
7.	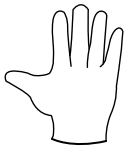	+	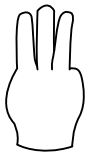	=		8

Copyright © 2012 Seen to be Heard™ (UK) Ltd. www.primarysign.com

Name:_____ Date: _____

Addition

Add the numbers that are signed below and write the answer in the answer box.

Question					Answer
1.	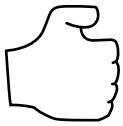	+	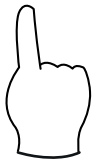	=	7
2.	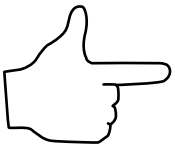	+	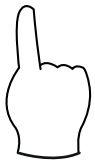	=	8
3.	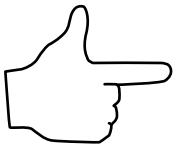	+	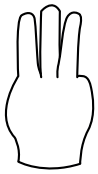	=	10
4.	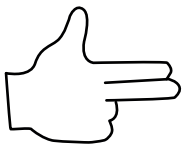	+	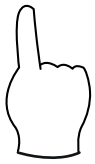	=	9
5.	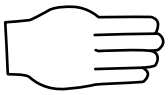	+	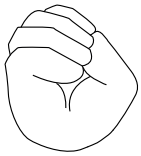	=	9
6.	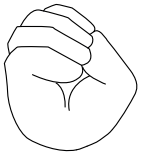	+	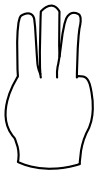	=	3
7.	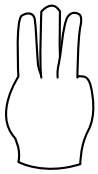	+	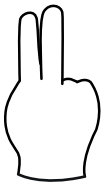	=	5

Copyright © 2012 Seen to be Heard™ (UK) Ltd. www.primarysign.com

Name:_____ Date: _____

Addition

Add the numbers that are signed below and write the answer in the answer box.

Question						Answer
1.	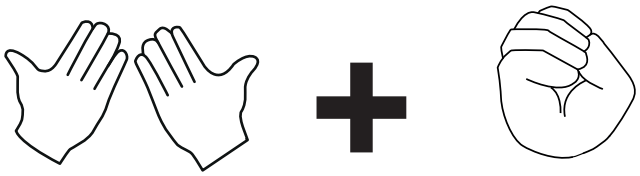	+	=	10
2.	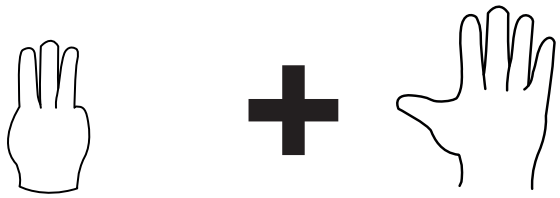	+	=	8
3.	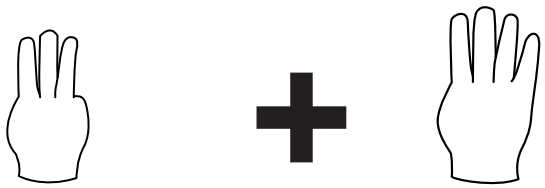	+	=	7
4.	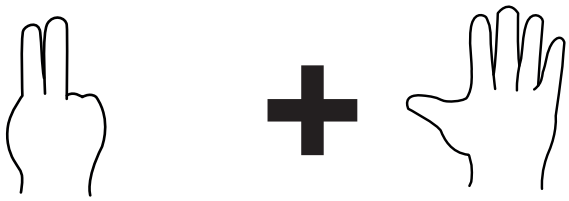	+	=	7
5.	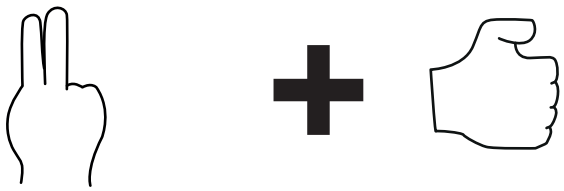	+	=	8
6.	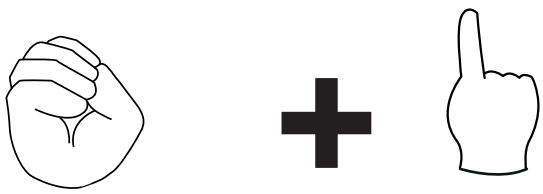	+	=	1
7.	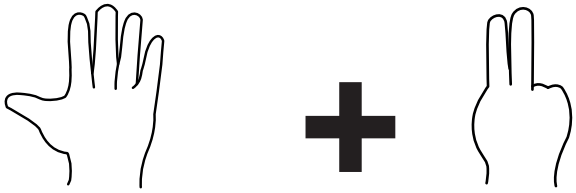	+	=	7

Copyright © 2012 Seen to be Heard™ (UK) Ltd. www.primarysign.com

Name:_____ Date: _____

Addition

Add the numbers that are signed below and write the answer in the answer box.

Question						Answer
1.	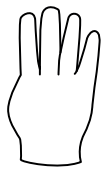	+	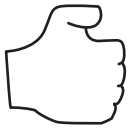	=		10
2.	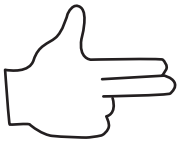	+	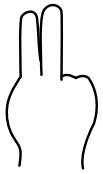	=		10
3.	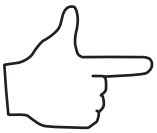	+	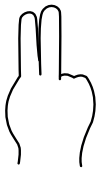	=		9
4.	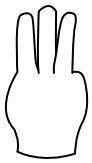	+	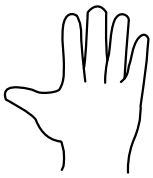	=		8
5.	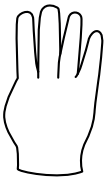	+	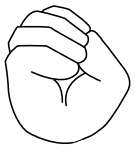	=		4
6.	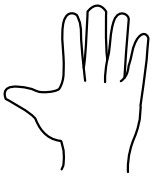	+	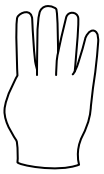	=		9
7.	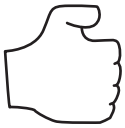	+	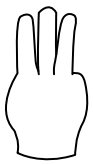	=		9

Copyright © 2012 Seen to be Heard™ (UK) Ltd. www.primarysign.com

Name:_____ Date: _____

Addition

Add the numbers that are signed below and write the answer in the answer box.

Question						Answer
1.	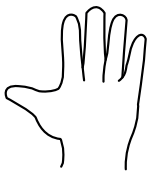	+	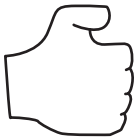	=		11
2.	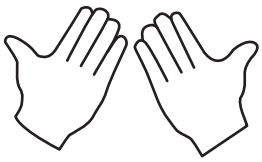	+	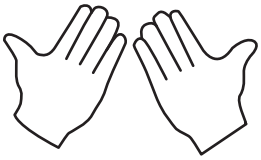	=		20
3.	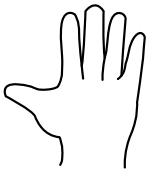	+	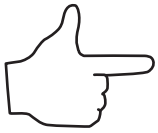	=		12
4.	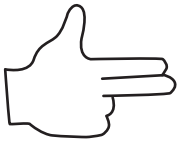	+	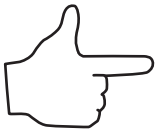	=		15
5.	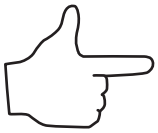	+	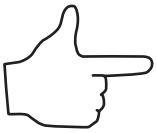	=		14
6.	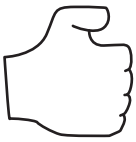	+	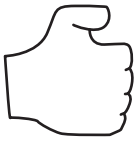	=		12
7.	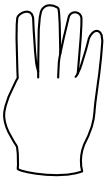	+	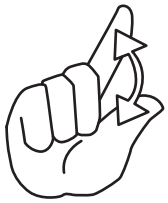	=		15

Copyright © 2012 Seen to be Heard™ (UK) Ltd. www.primarysign.com

Name:_____ Date: _____

Addition

Add the numbers that are signed below and write the answer in the answer box.

Question						Answer
1.	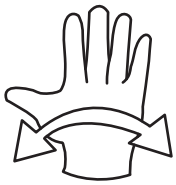	+	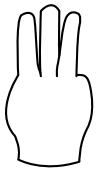	=		18
2.	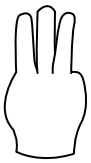	+	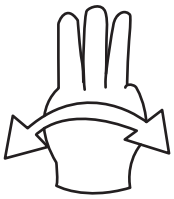	=		16
3.	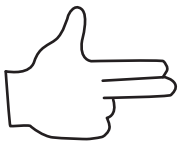	+	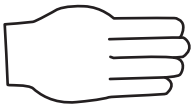	=		17
4.	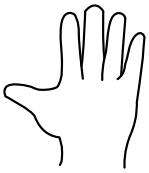	+	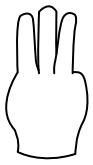	=		8
5.	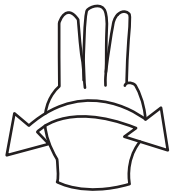	+	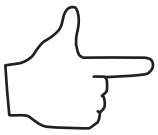	=		20
6.	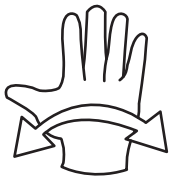	+	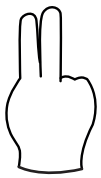	=		17
7.	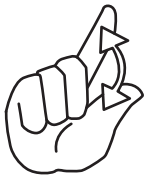	+	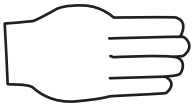	=		20

Copyright © 2012 Seen to be Heard™ (UK) Ltd. www.primarysign.com

Name:_____ Date: _____

Addition

Add the numbers that are signed below and write the answer in the answer box.

Question						Answer
1.	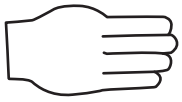	+	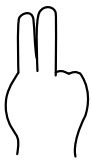	=		11
2.	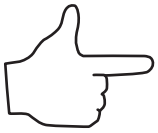	+	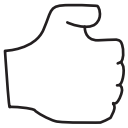	=		13
3.	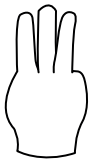	+	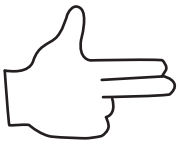	=		11
4.	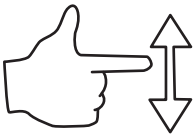	+	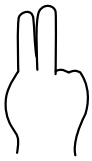	=		19
5.	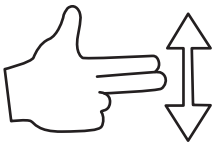	+	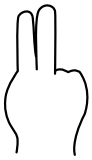	=		20
6.	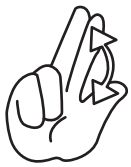	+	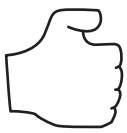	=		18
7.	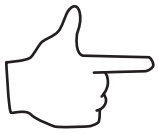	+	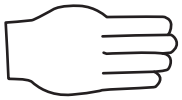	=		16

Copyright © 2012 Seen to be Heard™ (UK) Ltd. www.primarysign.com

Name:_____ Date: _____

Addition

Add the numbers that are signed below and write the answer in the answer box.

Question **Answer**

1. 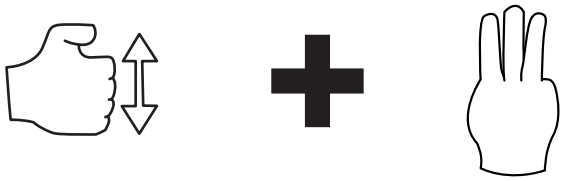 = 19

2. 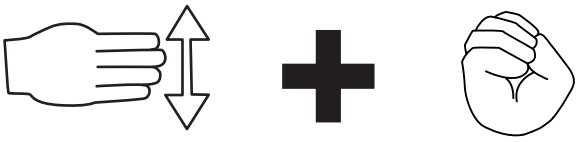 = 19

3. 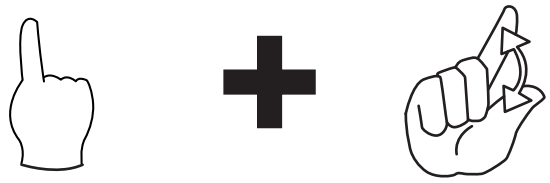 = 12

4. 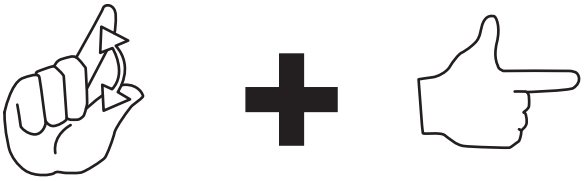 = 18

5. 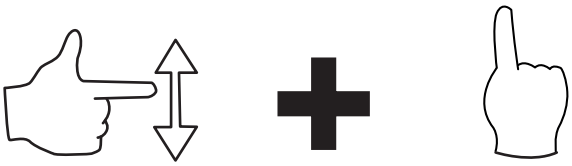 = 18

6. 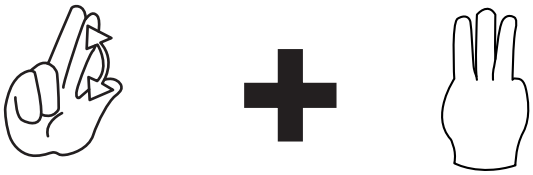 = 15

7. 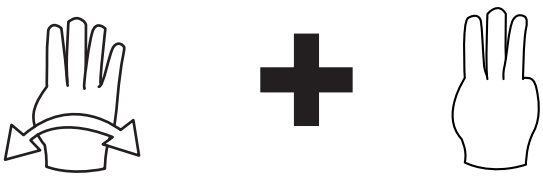 = 17

Copyright © 2012 Seen to be Heard™ (UK) Ltd. www.primarysign.com