Name:_____ Date: _____

Division

Add the numbers that are signed below and write the answer in the answer box.

Question **Answer**

1. 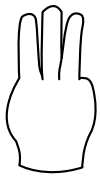 ÷ 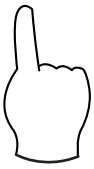 = _____

2. 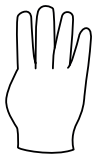 ÷ 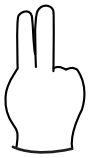 = _____

3. 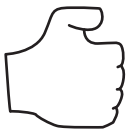 ÷ 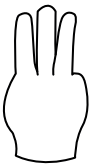 = _____

4. 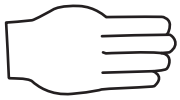 ÷ 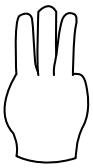 = _____

5. 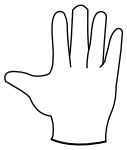 ÷ 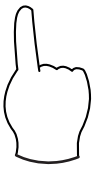 = _____

6. 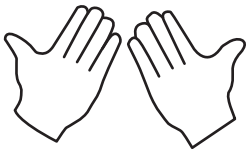 ÷ 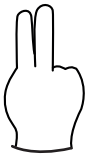 = _____

7. 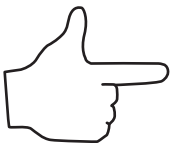 ÷ 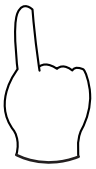 = _____

Copyright © 2012 Seen to be Heard™ (UK) Ltd. www.primarysign.com

Name:_____ Date: _____

Division

Add the numbers that are signed below and write the answer in the answer box.

Question **Answer**

1. 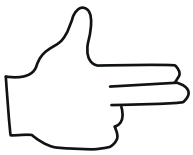 ÷ 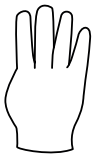 = ☐

2. 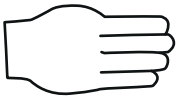 ÷ 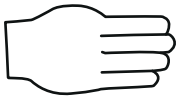 = ☐

3. 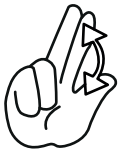 ÷ 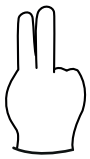 = ☐

4. 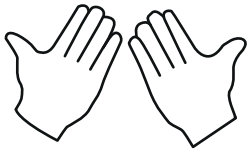 ÷ 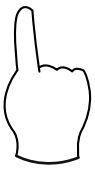 = ☐

5. 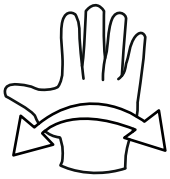 ÷ 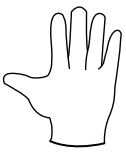 = ☐

6. 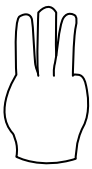 ÷ 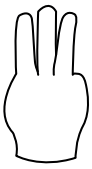 = ☐

7. 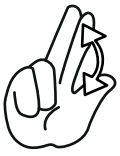 ÷ 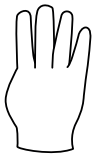 = ☐

Copyright © 2012 Seen to be Heard™ (UK) Ltd. www.primarysign.com

Name:_____ Date: _____

Division

Add the numbers that are signed below and write the answer in the answer box.

Question **Answer**

1. 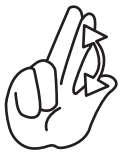 ÷ 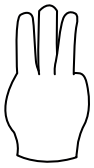 = _____

2. 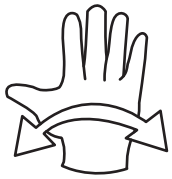 ÷ 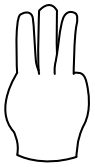 = _____

3. 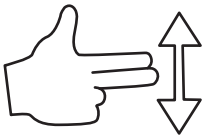 ÷ 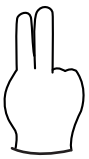 = _____

4. 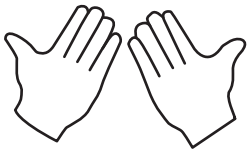 ÷ 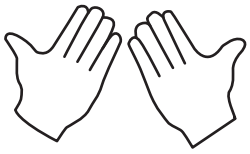 = _____

5. 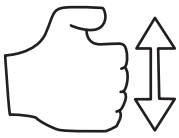 ÷ 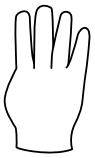 = _____

6. 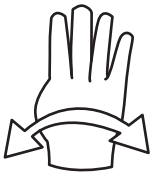 ÷ 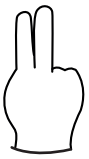 = _____

7. 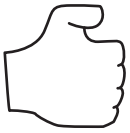 ÷ 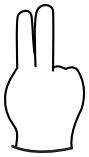 = _____

Copyright © 2012 Seen to be Heard™ (UK) Ltd. www.primarysign.com

Name:_____ Date: _____

Division

Add the numbers that are signed below and write the answer in the answer box.

Question					Answer
1.	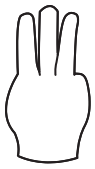	÷	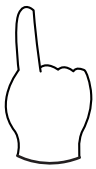	=	
2.	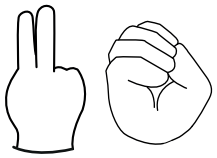	÷	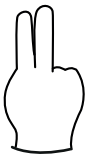	=	
3.	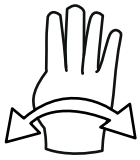	÷	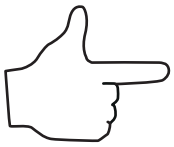	=	
4.	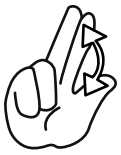	÷	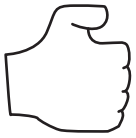	=	
5.	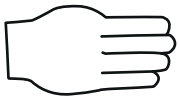	÷	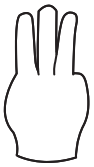	=	
6.	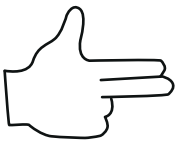	÷	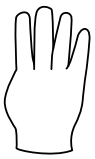	=	
7.	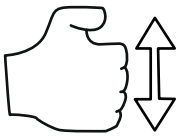	÷	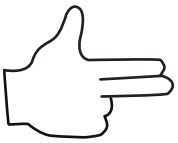	=	

Seen to Be Heard ©2011 www.primarysign.com

Name:_____ Date: _____

Division

Add the numbers that are signed below and write the answer in the answer box.

Question **Answer**

1. 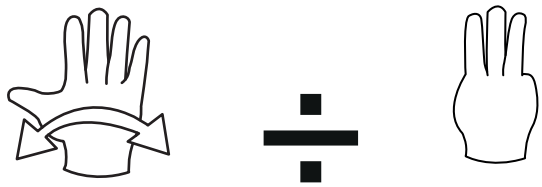 = ☐

2. 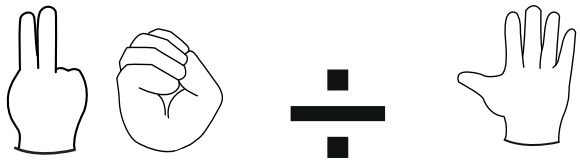 = ☐

3. 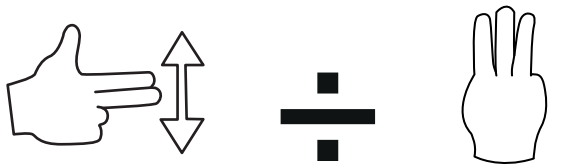 = ☐

4. 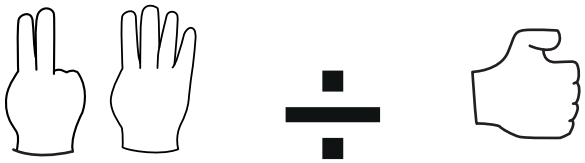 = ☐

5. 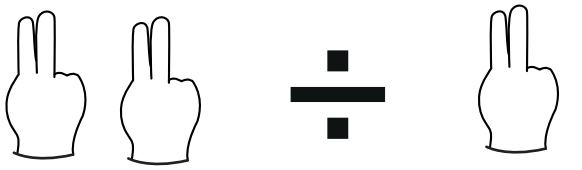 = ☐

6. 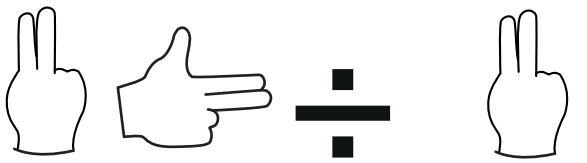 = ☐

7. 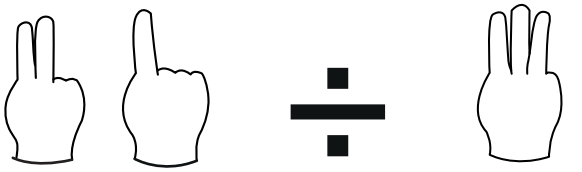 = ☐

Copyright © 2012 Seen to be Heard™ (UK) Ltd. www.primarysign.com

Name:_____ Date: _____

Division

Add the numbers that are signed below and write the answer in the answer box.

Question **Answer**

1. 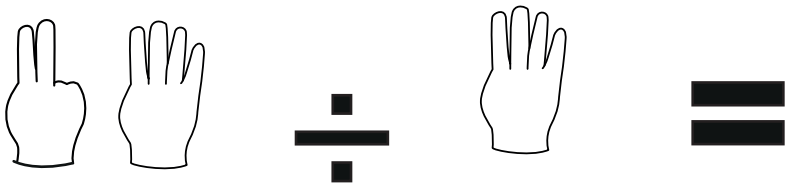

2. 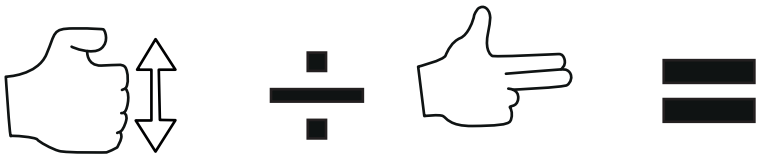

3. 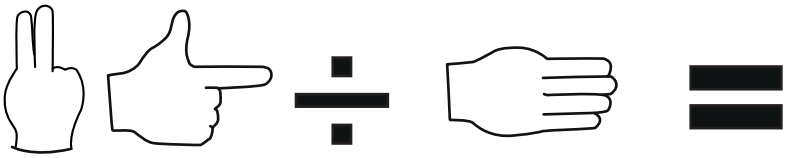

4. 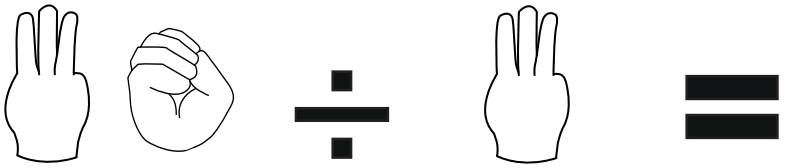

5. 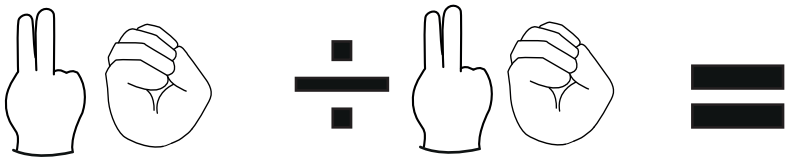

6. 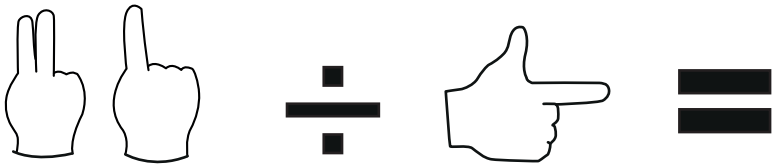

7. 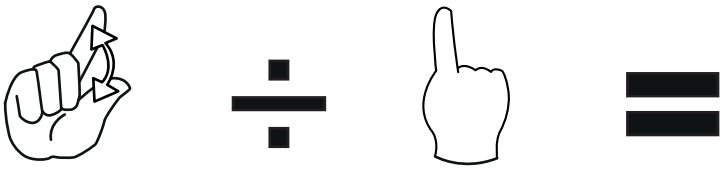

Copyright © 2012 Seen to be Heard™ (UK) Ltd. www.primarysign.com

Name:_____ Date: _____

Division

Add the numbers that are signed below and write the answer in the answer box.

Question **Answer**

1. 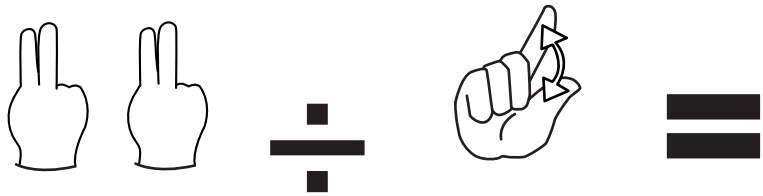

2. 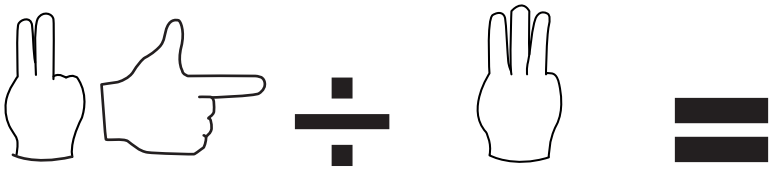

3. 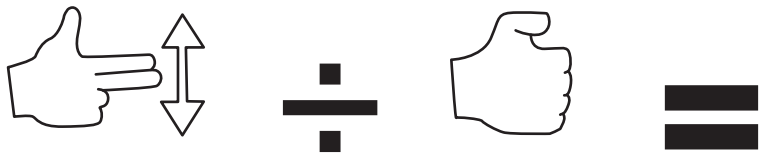

4. 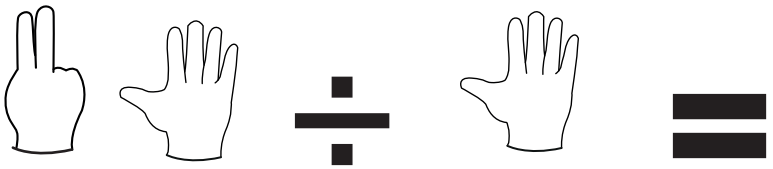

5. 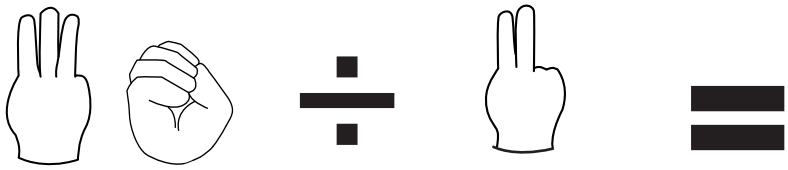

6. 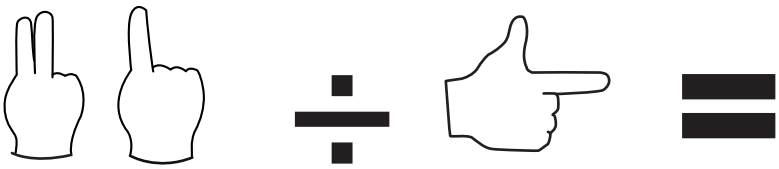

7. 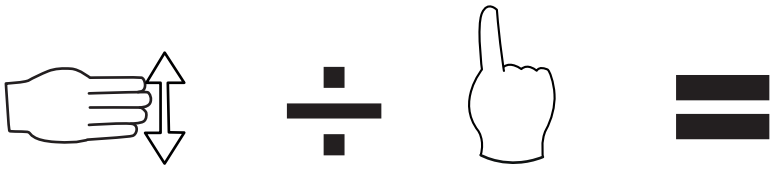

Copyright © 2012 Seen to be Heard™ (UK) Ltd. www.primarysign.com

Name:_____ Date: _____

Division

Add the numbers that are signed below and write the answer in the answer box.

Question **Answer**

1. 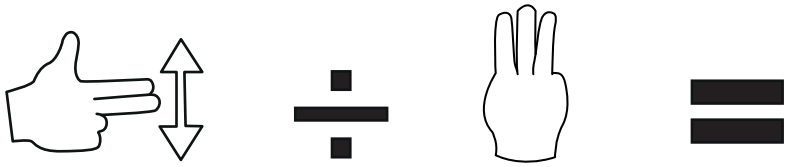 ÷ = ☐

2. 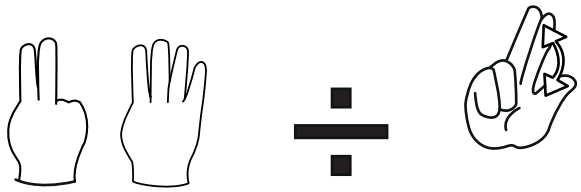 ÷ = ☐

3. 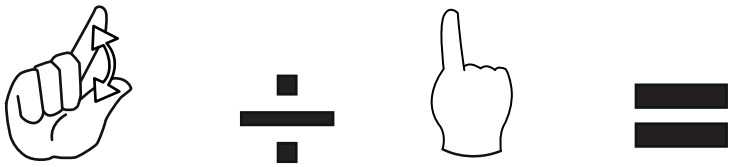 ÷ = ☐

4. 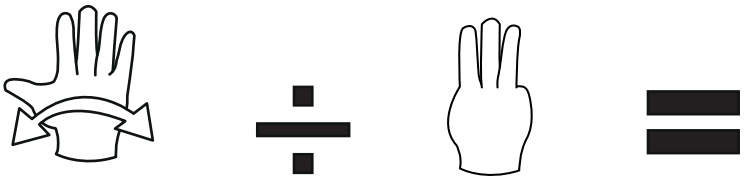 ÷ = ☐

5. 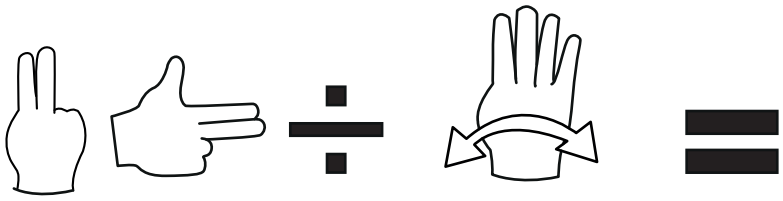 ÷ = ☐

6. 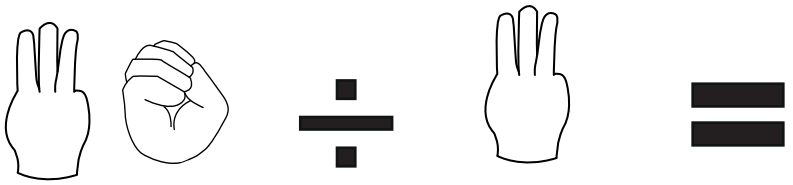 ÷ = ☐

7. 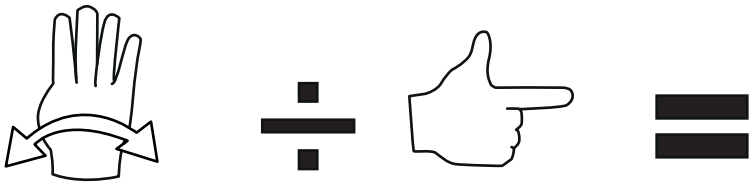 ÷ = ☐

Copyright © 2012 Seen to be Heard™ (UK) Ltd. www.primarysign.com