Name:_____ Date: _____

Division

Add the numbers that are signed below and write the answer in the answer box.

Question						Answer
1.	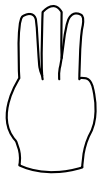	÷	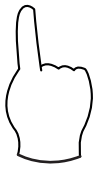	=		3
2.	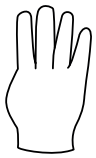	÷	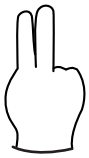	=		2
3.	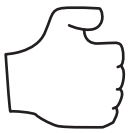	÷	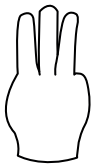	=		2
4.	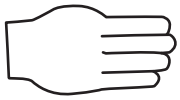	÷	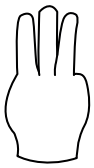	=		3
5.	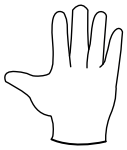	÷	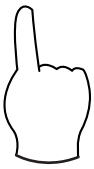	=		5
6.	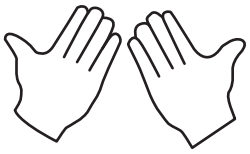	÷	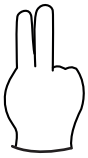	=		5
7.	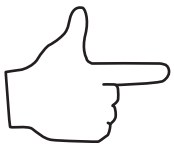	÷	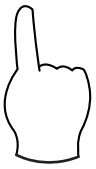	=		7

Copyright © 2012 Seen to be Heard™ (UK) Ltd. www.primarysign.com

Name:_____ Date: _____

Division

Add the numbers that are signed below and write the answer in the answer box.

Question						Answer
1.	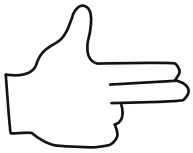	÷	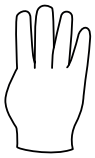	=		2
2.	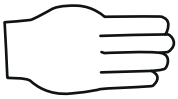	÷	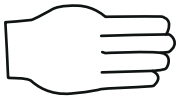	=		1
3.	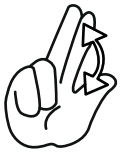	÷	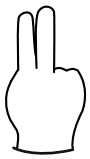	=		6
4.	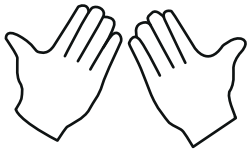	÷	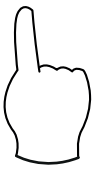	=		10
5.	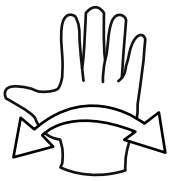	÷	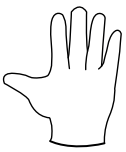	=		3
6.	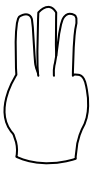	÷	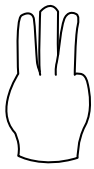	=		1
7.	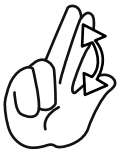	÷	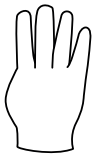	=		3

Copyright © 2012 Seen to be Heard™ (UK) Ltd. www.primarysign.com

Name:_____ Date: _____

Division

Add the numbers that are signed below and write the answer in the answer box.

Question						Answer
1.	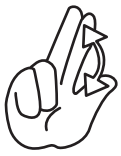	÷	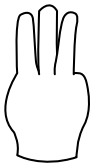	=		4
2.	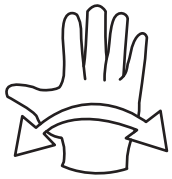	÷	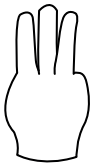	=		5
3.	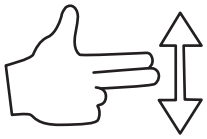	÷	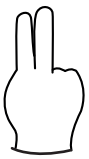	=		9
4.	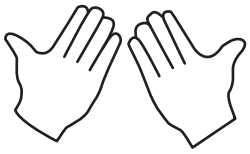	÷	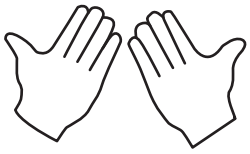	=		1
5.	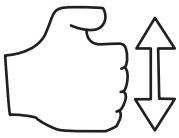	÷	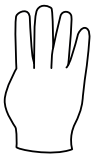	=		4
6.	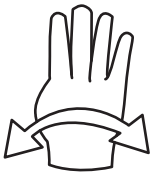	÷	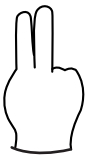	=		7
7.	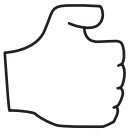	÷	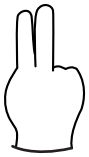	=		3

Copyright © 2012 Seen to be Heard™ (UK) Ltd. www.primarysign.com

Name:_____ Date: _____

Division

Add the numbers that are signed below and write the answer in the answer box.

Question						Answer
1.	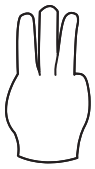	÷	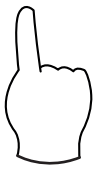	=		3
2.	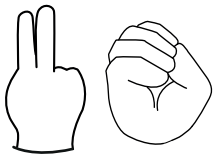	÷	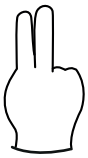	=		10
3.	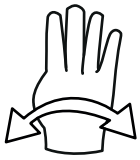	÷	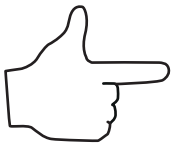	=		2
4.	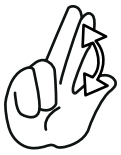	÷	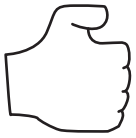	=		2
5.	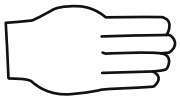	÷	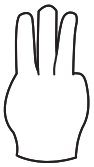	=		3
6.	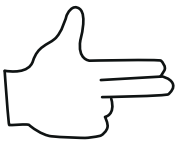	÷	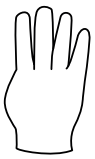	=		2
7.	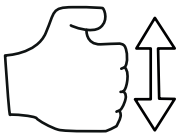	÷	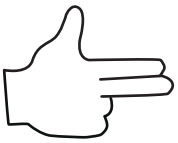	=		2

Seen to Be Heard ©2011 www.primarysign.com

Name:_____ Date: _____

Division

Add the numbers that are signed below and write the answer in the answer box.

Question						Answer
1.	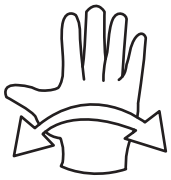	÷	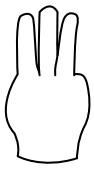	=		5
2.	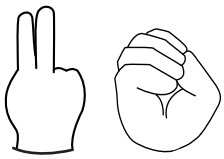	÷	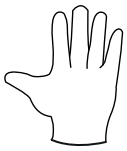	=		4
3.	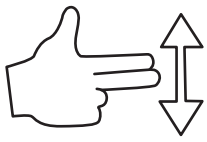	÷	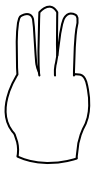	=		6
4.	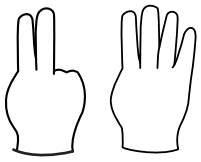	÷	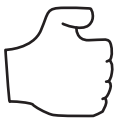	=		4
5.	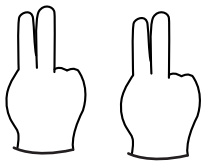	÷	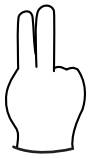	=		11
6.	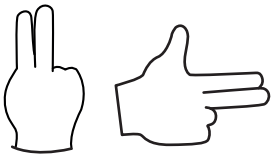	÷	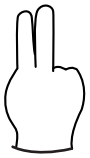	=		14
7.	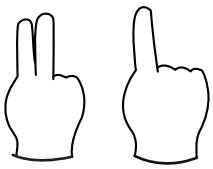	÷	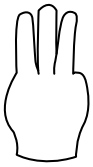	=		7

Copyright © 2012 Seen to be Heard™ (UK) Ltd. www.primarysign.com

Name:_____ Date: _____

Division

Add the numbers that are signed below and write the answer in the answer box.

Question						Answer
1.	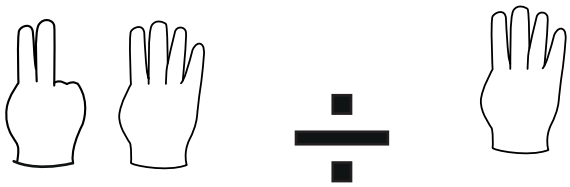	÷		=		6
2.	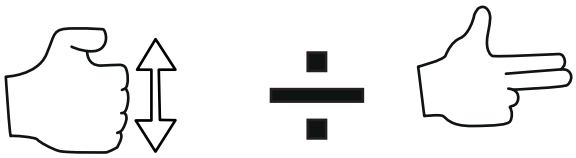	÷		=		2
3.	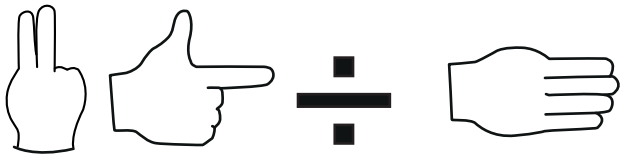	÷		=		3
4.	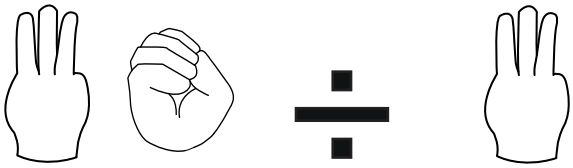	÷		=		10
5.	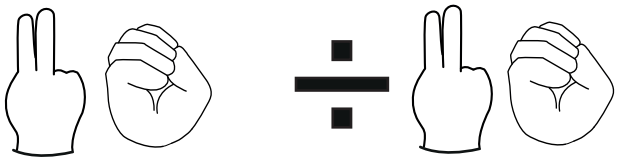	÷		=		1
6.	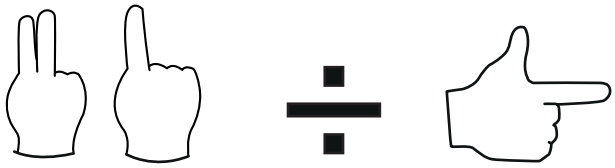	÷		=		3
7.	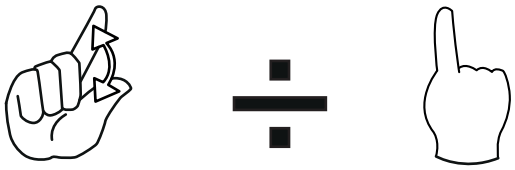	÷		=		11

Copyright © 2012 Seen to be Heard™ (UK) Ltd. www.primarysign.com

Name:_____ Date: _____

Division

Add the numbers that are signed below and write the answer in the answer box.

Question	Answer
1. 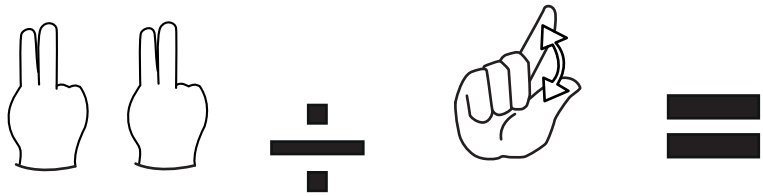	2
2. 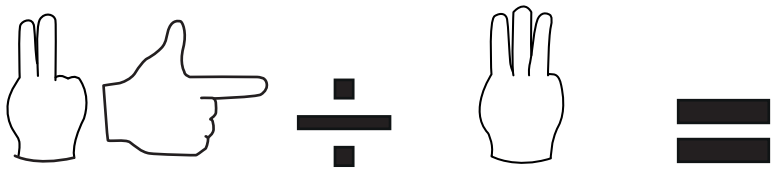	9
3. 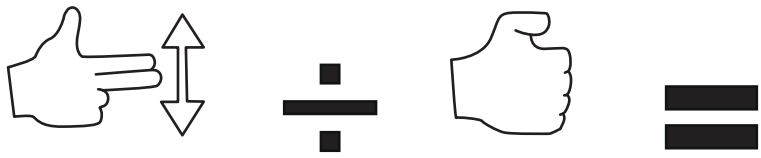	3
4. 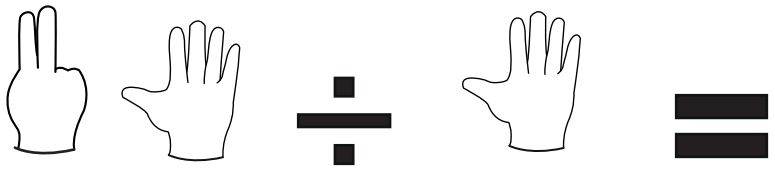	5
5. 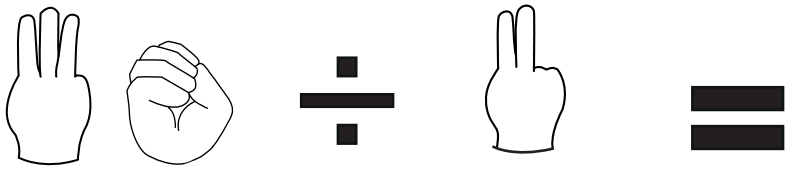	15
6. 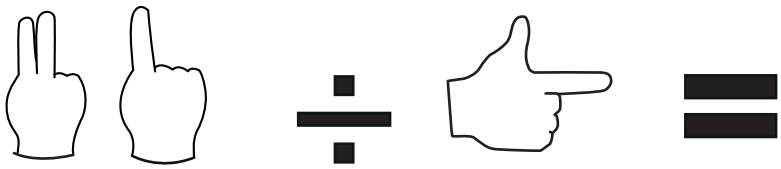	3
7. 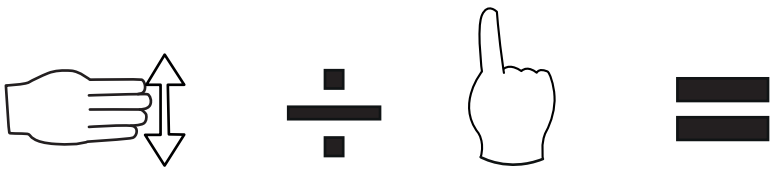	19

Copyright © 2012 Seen to be Heard™ (UK) Ltd. www.primarysign.com

Name:_____ Date: _____

Division

Add the numbers that are signed below and write the answer in the answer box.

Question						Answer
1.	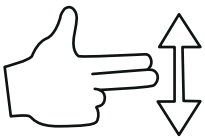	÷	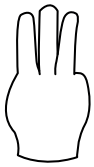	=		6
2.	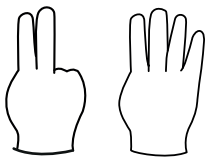	÷	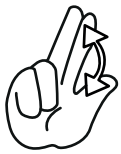	=		2
3.	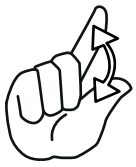	÷	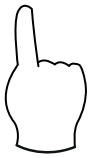	=		11
4.	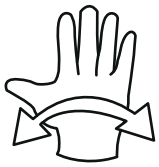	÷	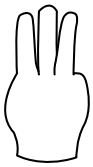	=		5
5.	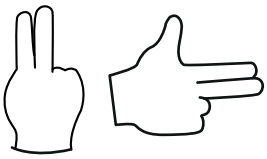	÷	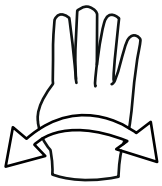	=		2
6.	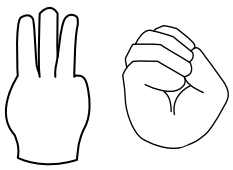	÷	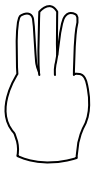	=		10
7.	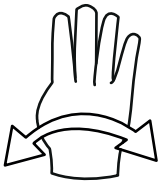	÷	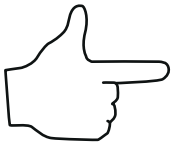	=		2

Copyright © 2012 Seen to be Heard™ (UK) Ltd. www.primarysign.com