Name:_____ Date: _____

Multiplication

Add the numbers that are signed below and write the answer in the answer box.

Question **Answer**

1. 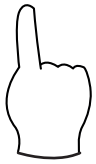 X 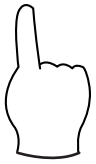 = ☐

2. 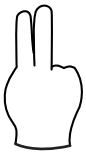 X 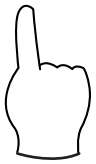 = ☐

3. 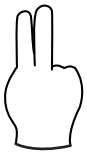 X 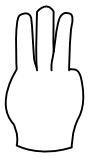 = ☐

4. 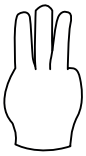 X 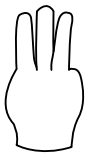 = ☐

5. 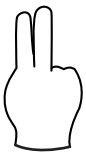 X 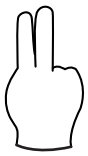 = ☐

6. 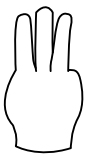 X 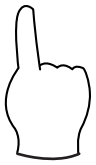 = ☐

7. 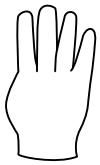 X 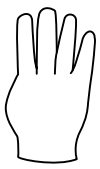 = ☐

Copyright © 2012 Seen to be Heard™ (UK) Ltd. www.primarysign.com

Name:_____ Date: _____

Multiplication

Add the numbers that are signed below and write the answer in the answer box.

Question **Answer**

1. 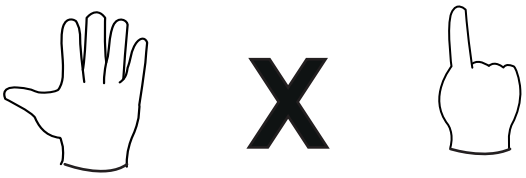 = ☐

2. 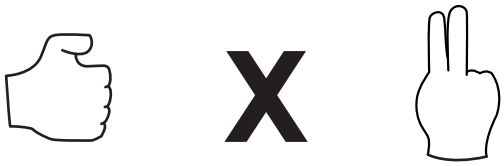 = ☐

3. 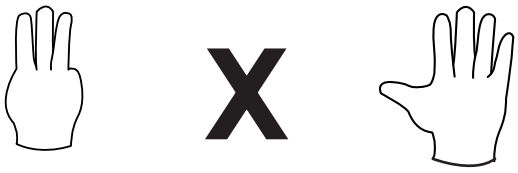 = ☐

4. 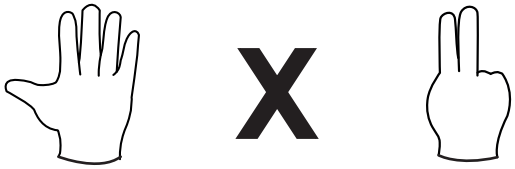 = ☐

5. 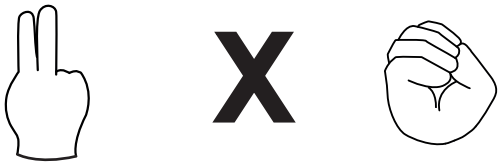 = ☐

6. 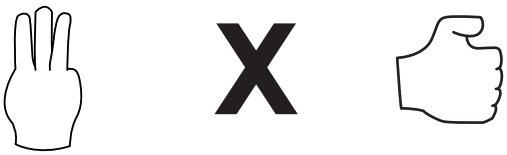 = ☐

7. 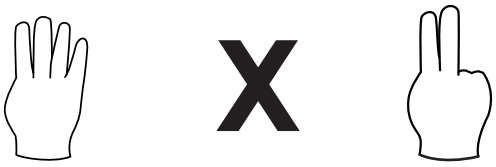 = ☐

Copyright © 2012 Seen to be Heard™ (UK) Ltd. www.primarysign.com

Name:_____ Date: _____

Multiplication

Add the numbers that are signed below and write the answer in the answer box.

Question **Answer**

1. 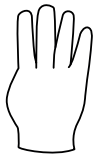 X 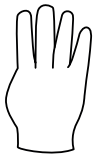 = ☐

2. 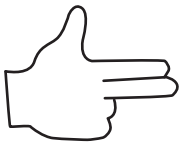 X 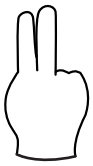 = ☐

3. 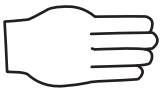 X 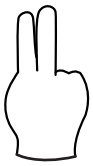 = ☐

4. 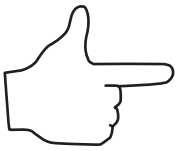 X 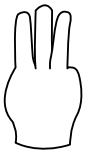 = ☐

5. 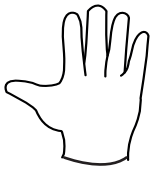 X 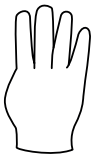 = ☐

6. 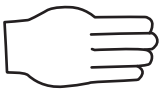 X 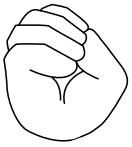 = ☐

7. 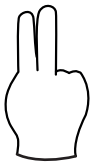 X 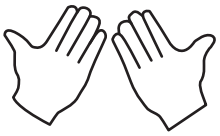 = ☐

Copyright © 2012 Seen to be Heard™ (UK) Ltd. www.primarysign.com

Name:_____ Date: _____

Multiplocation

Add the numbers that are signed below and write the answer in the answer box.

Question **Answer**

1. 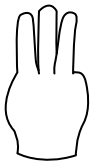 X 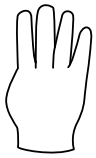 = _____

2. 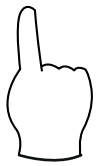 X 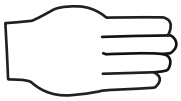 = _____

3. 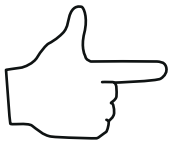 X 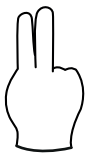 = _____

4. 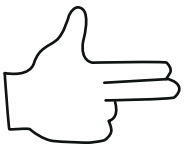 X 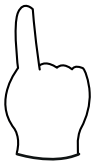 = _____

5. 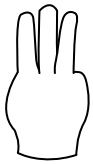 X 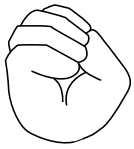 = _____

6. 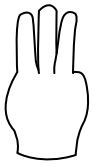 X 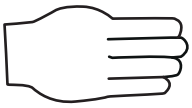 = _____

7. 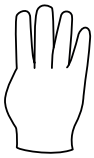 X 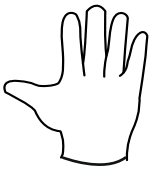 = _____

Copyright © 2012 Seen to be Heard™ (UK) Ltd. www.primarysign.com

Name:_____ Date: _____

Multiplication

Add the numbers that are signed below and write the answer in the answer box.

Question **Answer**

1. 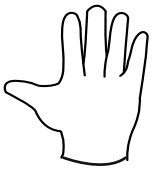 X 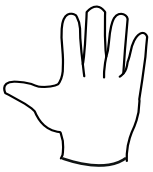 = ☐

2. 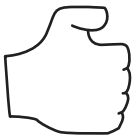 X 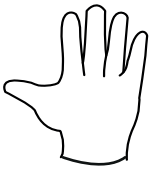 = ☐

3. 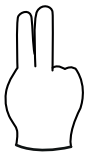 X 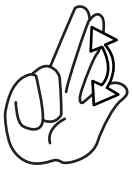 = ☐

4. 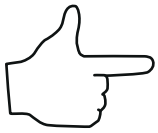 X 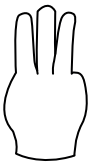 = ☐

5. 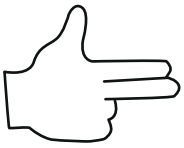 X 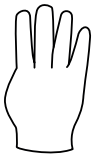 = ☐

6. 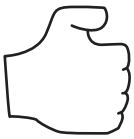 X 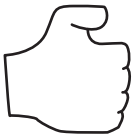 = ☐

7. 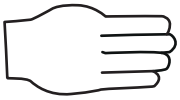 X 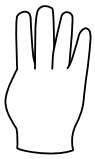 = ☐

Copyright © 2012 Seen to be Heard™ (UK) Ltd. www.primarysign.com

Name:_____ Date: _____

Multiplication

Add the numbers that are signed below and write the answer in the answer box.

Question **Answer**

1. 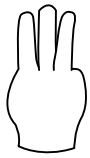 **X** 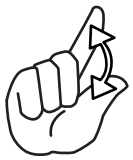 **=** _____

2. 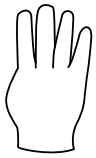 **X** 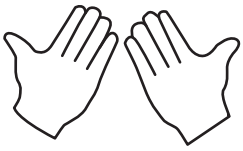 **=** _____

3. 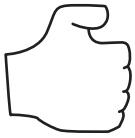 **X** 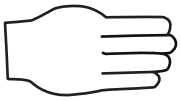 **=** _____

4. 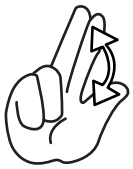 **X** 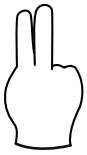 **=** _____

5. 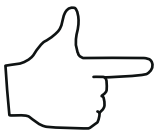 **X** 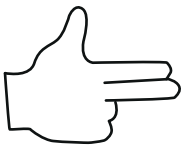 **=** _____

6. 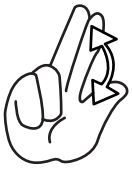 **X** 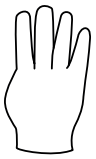 **=** _____

7. 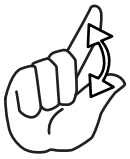 **X** 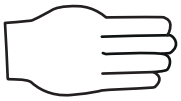 **=** _____

Copyright © 2012 Seen to be Heard™ (UK) Ltd. www.primarysign.com

Name:_____ Date: _____

Multiplication

Add the numbers that are signed below and write the answer in the answer box.

Question **Answer**

1. 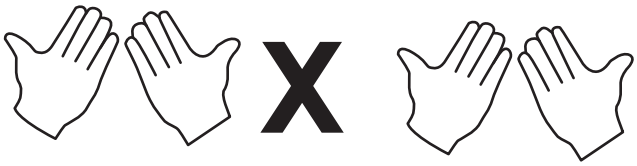 X = ☐

2. 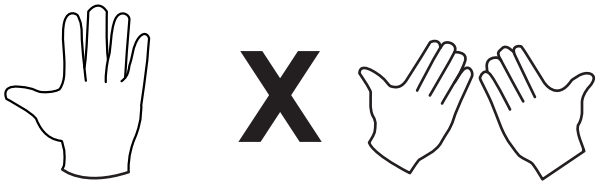 X = ☐

3. 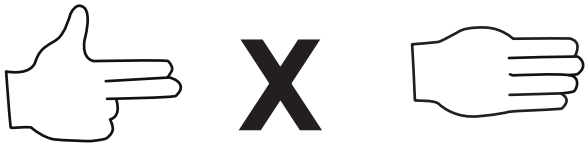 X = ☐

4. 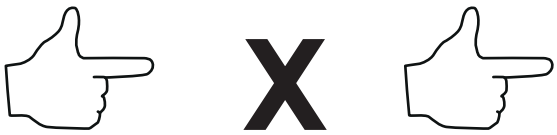 X = ☐

5. 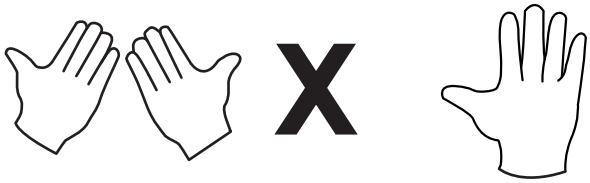 X = ☐

6. 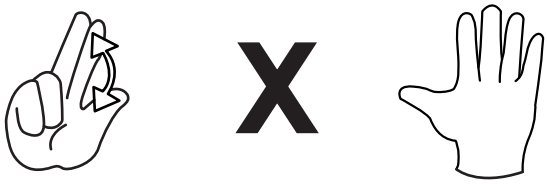 X = ☐

7. 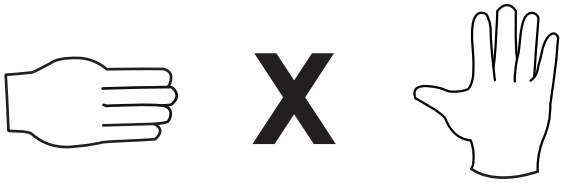 X = ☐

Copyright © 2012 Seen to be Heard™ (UK) Ltd. www.primarysign.com

Name:_____ Date: _____

Multiplication

Add the numbers that are signed below and write the answer in the answer box.

Question **Answer**

1. 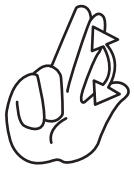 X 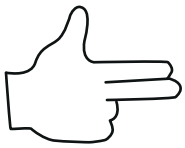 = _____

2. 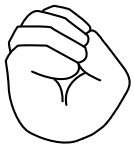 X 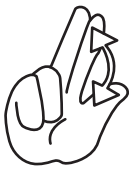 = _____

3. 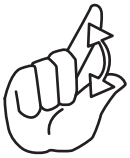 X 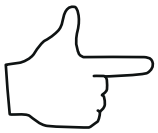 = _____

4. 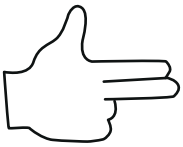 X 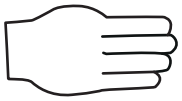 = _____

5. 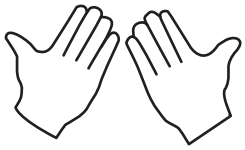 X 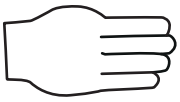 = _____

6. 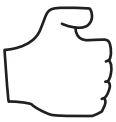 X 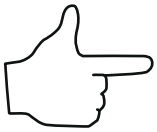 = _____

7. 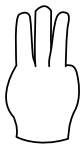 X 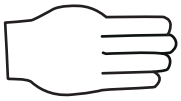 = _____

Copyright © 2012 Seen to be Heard™ (UK) Ltd. www.primarysign.com