Name:_____ Date: _____

Multiplication

Add the numbers that are signed below and write the answer in the answer box.

Question						Answer
1.	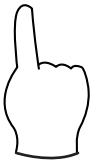	X	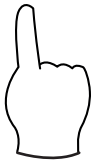	=		1
2.	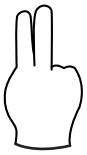	X	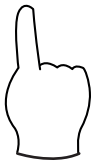	=		2
3.	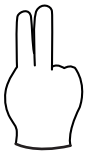	X	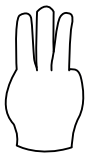	=		6
4.	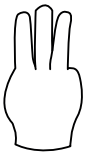	X	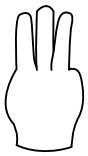	=		9
5.	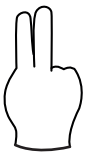	X	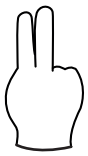	=		4
6.	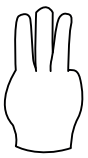	X	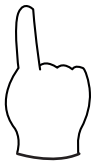	=		3
7.	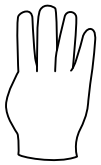	X	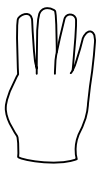	=		16

Copyright © 2012 Seen to be Heard™ (UK) Ltd. www.primarysign.com

Name:_____ Date: _____

Multiplication

Add the numbers that are signed below and write the answer in the answer box.

Question						Answer
1.	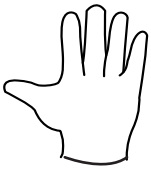	X	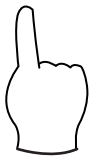	=		5
2.	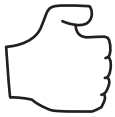	X	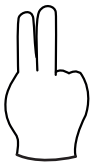	=		12
3.	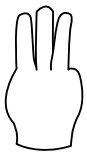	X	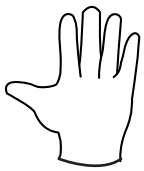	=		15
4.	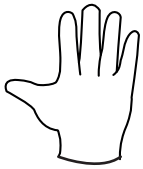	X	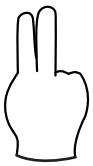	=		10
5.	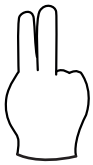	X	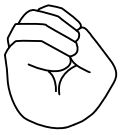	=		0
6.	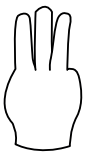	X	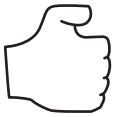	=		18
7.	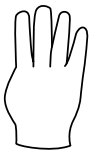	X	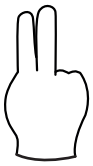	=		8

Copyright © 2012 Seen to be Heard™ (UK) Ltd. www.primarysign.com

Name:_____ Date: _____

Multiplication

Add the numbers that are signed below and write the answer in the answer box.

Question						Answer
1.	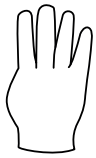	X	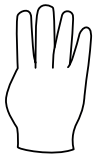	=		16
2.	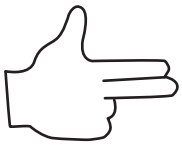	X	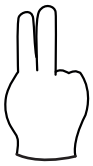	=		16
3.	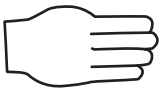	X	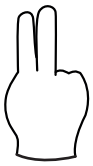	=		18
4.	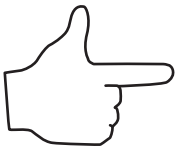	X	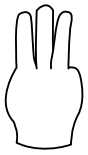	=		21
5.	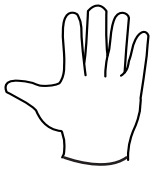	X	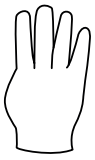	=		20
6.	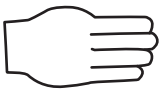	X	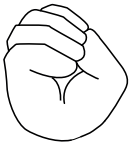	=		0
7.	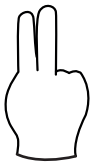	X	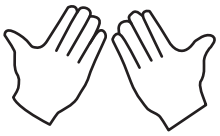	=		20

Copyright © 2012 Seen to be Heard™ (UK) Ltd. www.primarysign.com

Name:_____ Date: _____

Multiplocation

Add the numbers that are signed below and write the answer in the answer box.

Question						Answer
1.	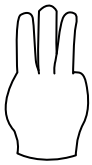	X	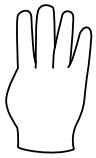	=		12
2.	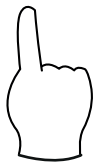	X	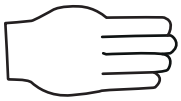	=		9
3.	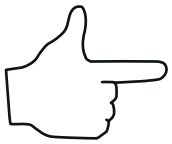	X	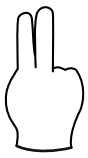	=		14
4.	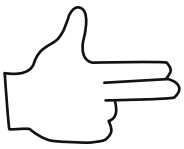	X	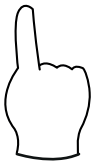	=		8
5.	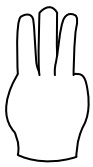	X	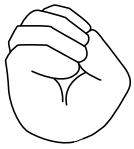	=		0
6.	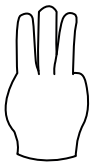	X	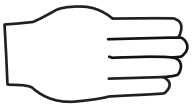	=		27
7.	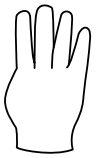	X	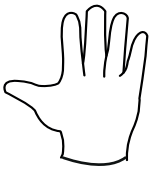	=		20

Copyright © 2012 Seen to be Heard™ (UK) Ltd. www.primarysign.com

Name:_____ Date: _____

Multiplication

Add the numbers that are signed below and write the answer in the answer box.

Question						Answer
1.	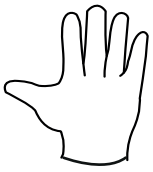	X	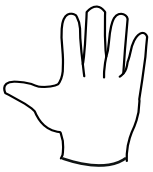	=		25
2.	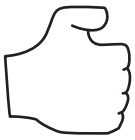	X	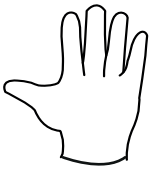	=		30
3.	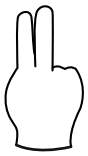	X	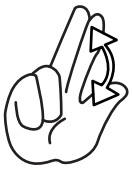	=		24
4.	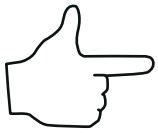	X	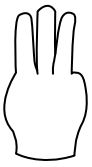	=		21
5.	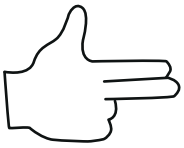	X	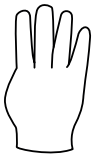	=		32
6.	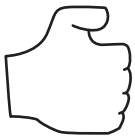	X	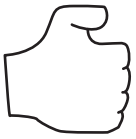	=		36
7.	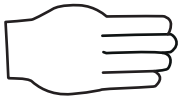	X	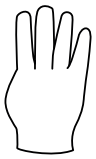	=		36

Copyright © 2012 Seen to be Heard™ (UK) Ltd. www.primarysign.com

Name:_____ Date: _____

Multiplication

Add the numbers that are signed below and write the answer in the answer box.

Question						Answer
1.	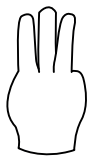	X	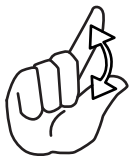	=		33
2.	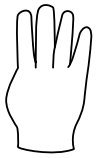	X	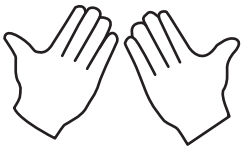	=		40
3.	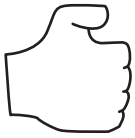	X	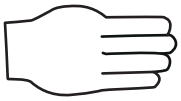	=		54
4.	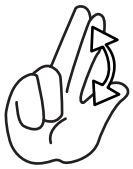	X	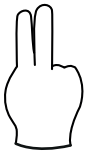	=		24
5.	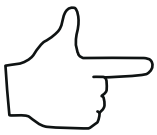	X	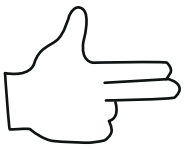	=		56
6.	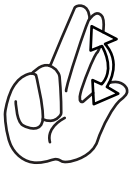	X	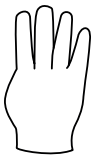	=		48
7.	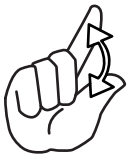	X	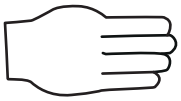	=		99

Copyright © 2012 Seen to be Heard™ (UK) Ltd. www.primarysign.com

Name:_____ Date: _____

Multiplication

Add the numbers that are signed below and write the answer in the answer box.

Question						Answer
1.	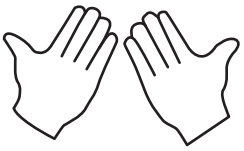	X	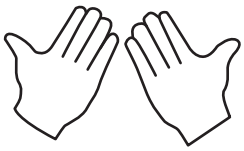	=		100
2.	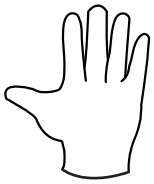	X	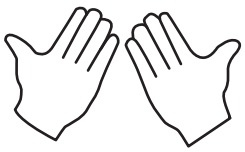	=		50
3.	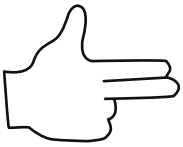	X	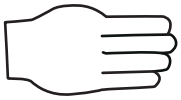	=		72
4.	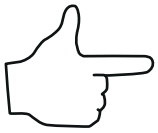	X	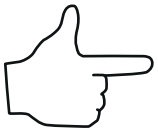	=		49
5.	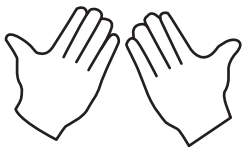	X	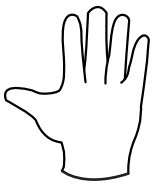	=		50
6.	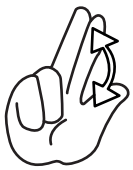	X	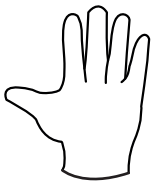	=		60
7.	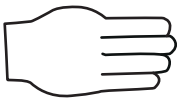	X	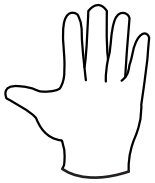	=		45

Copyright © 2012 Seen to be Heard™ (UK) Ltd. www.primarysign.com

Name:_____ Date: _____

Multiplication

Add the numbers that are signed below and write the answer in the answer box.

Question						Answer
1.	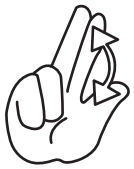	X	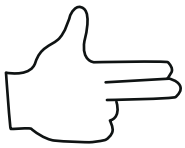	=		96
2.	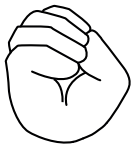	X	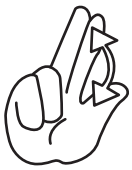	=		0
3.	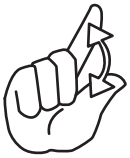	X	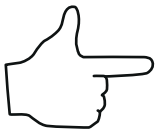	=		77
4.	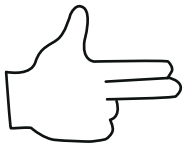	X	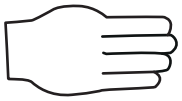	=		72
5.	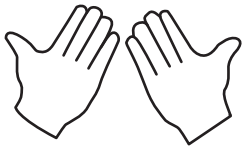	X	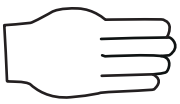	=		90
6.	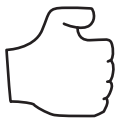	X	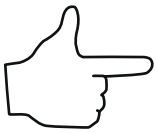	=		42
7.	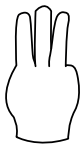	X	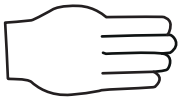	=		27

Copyright © 2012 Seen to be Heard™ (UK) Ltd. www.primarysign.com