Name:_____ Date: _____

Missing Number

Work out the number sequences below and fill in the missing number.

Question

1. 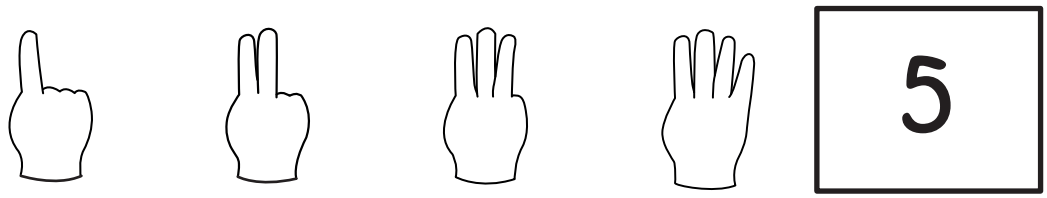

2. 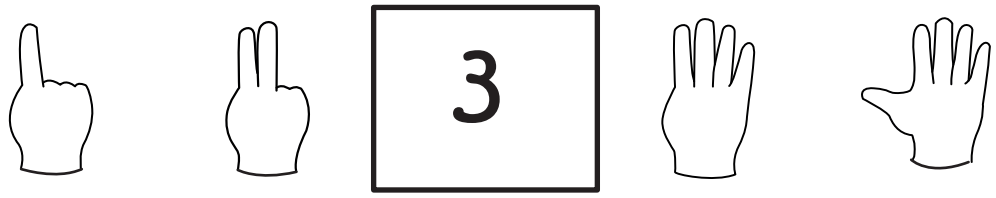

3. 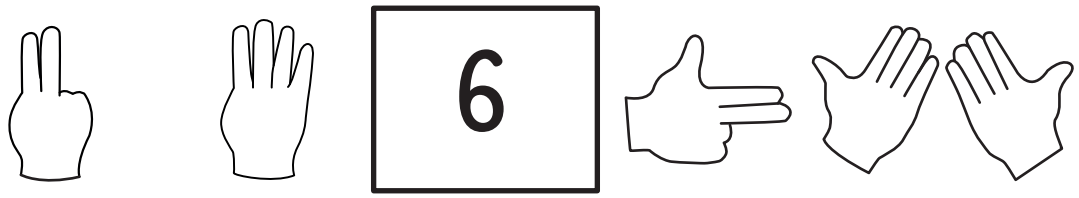

4. 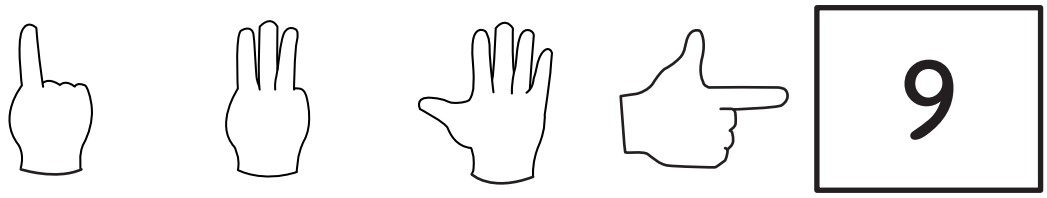

5. 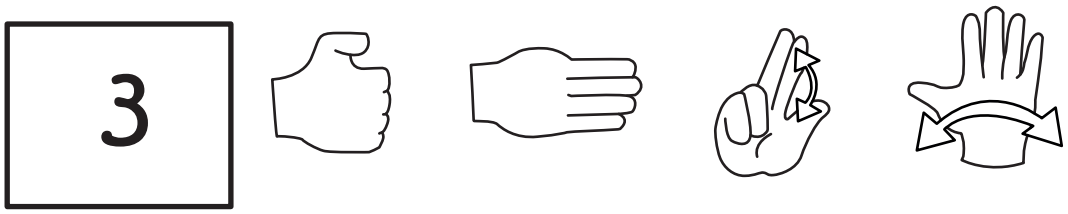

6. 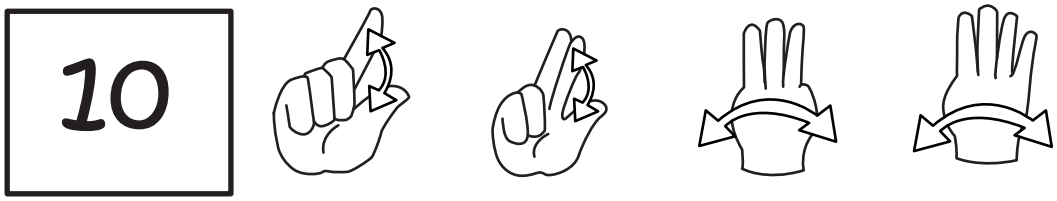

Copyright © 2012 Seen to be Heard™ (UK) Ltd. www.primarysign.com

Name:_____ Date: _____

Missing Number

Work out the number sequences below and fill in the missing number.

Question

1. 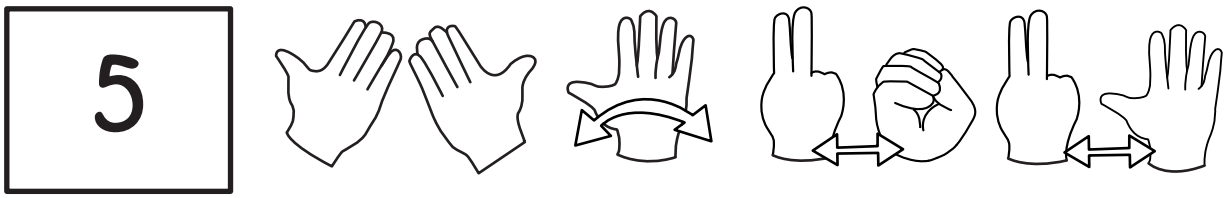

2. 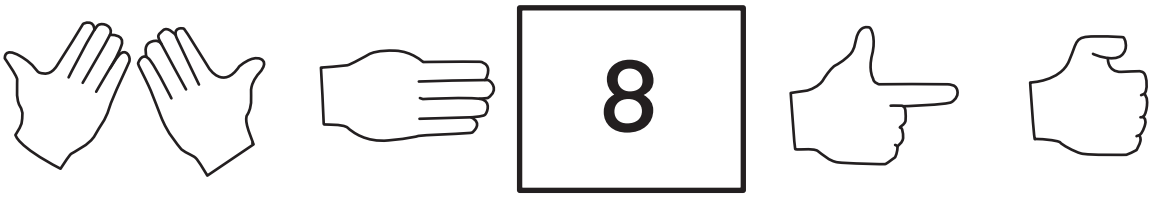

3. 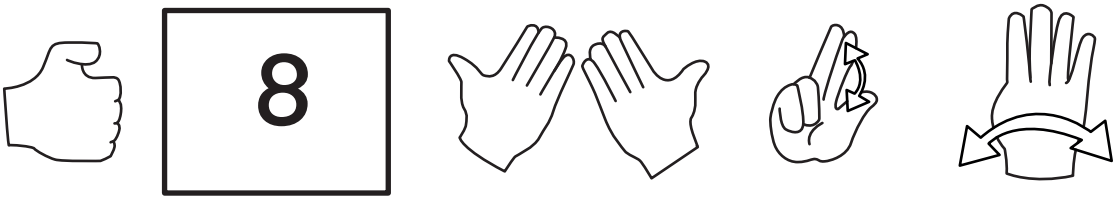

4. 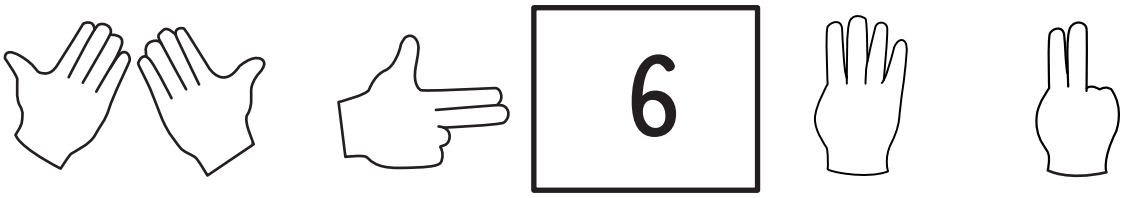

5. 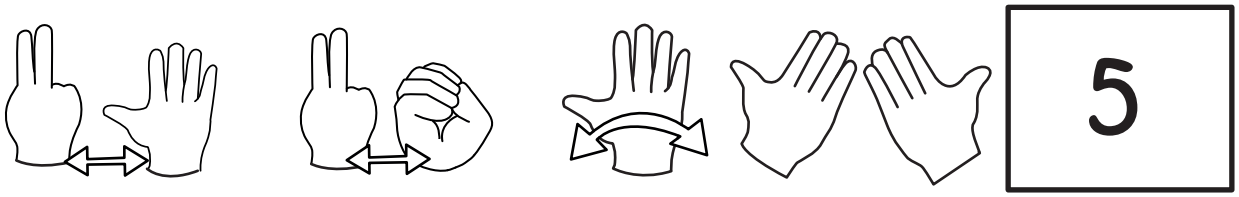

6. 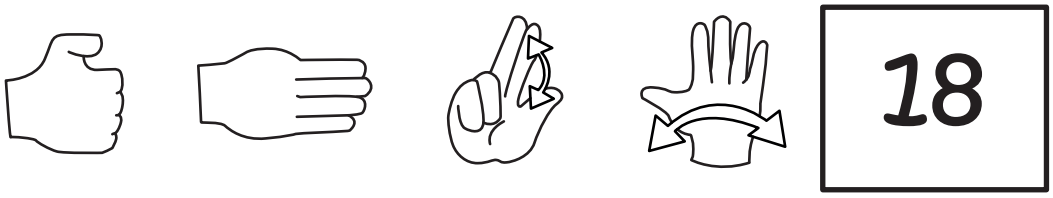

Copyright © 2012 Seen to be Heard™ (UK) Ltd. www.primarysign.com

Name:_____ Date: _____

Missing Number

Work out the number sequences below and fill in the missing number.

Question

1. 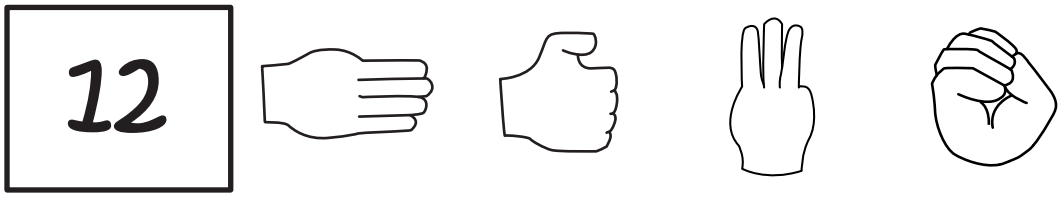

2. 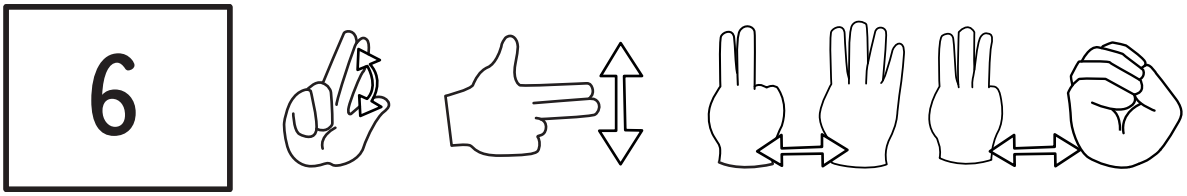

3. 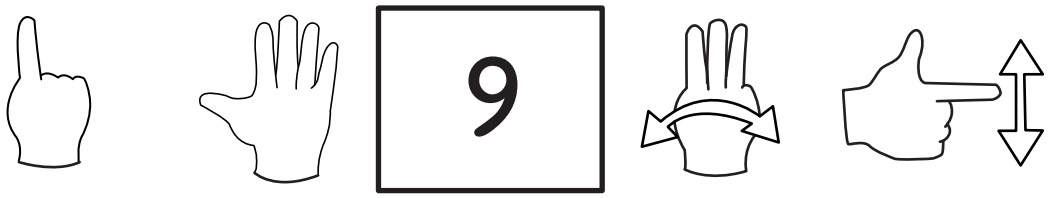

4. 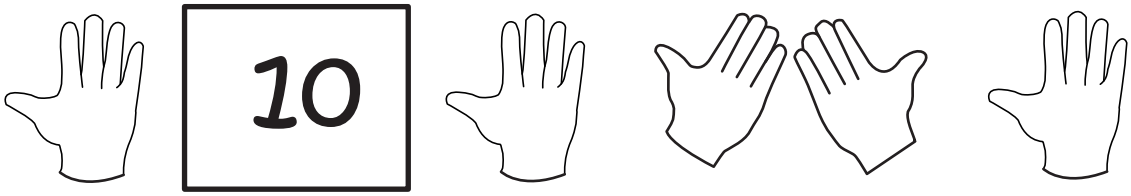

5. 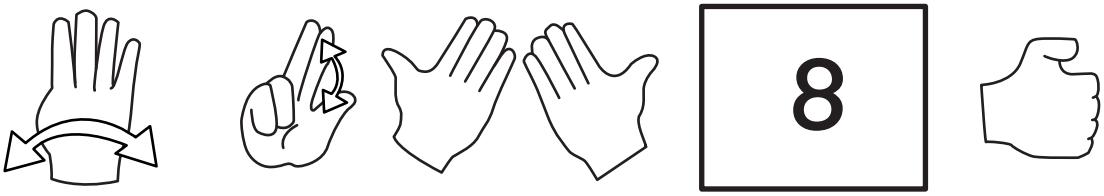

6. 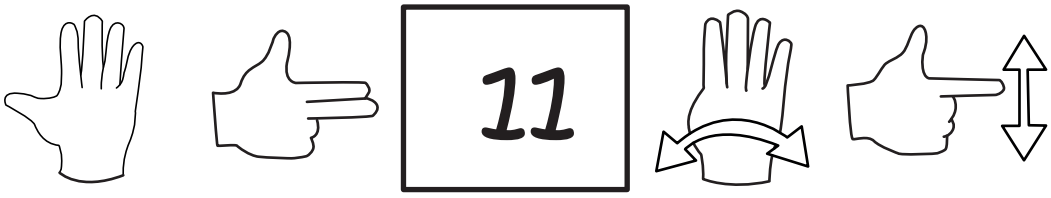

Copyright © 2012 Seen to be Heard™ (UK) Ltd. www.primarysign.com

Name:_____ Date: _____

Missing Number

Work out the number sequences below and fill in the missing number.

Question

1. 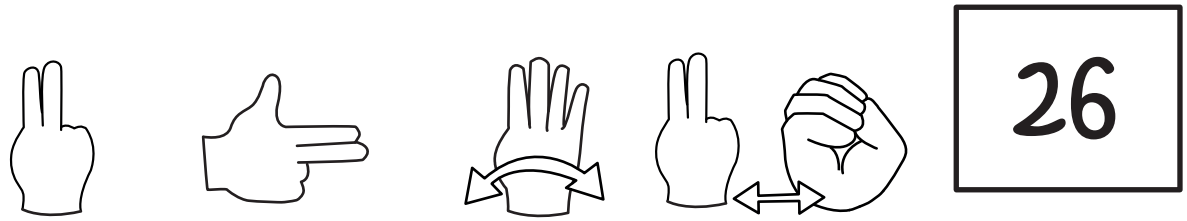

2. 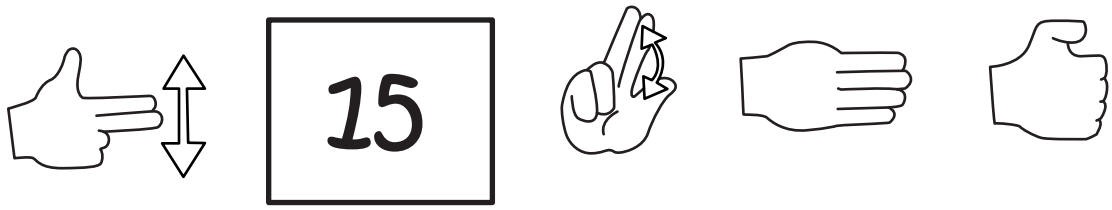

3. 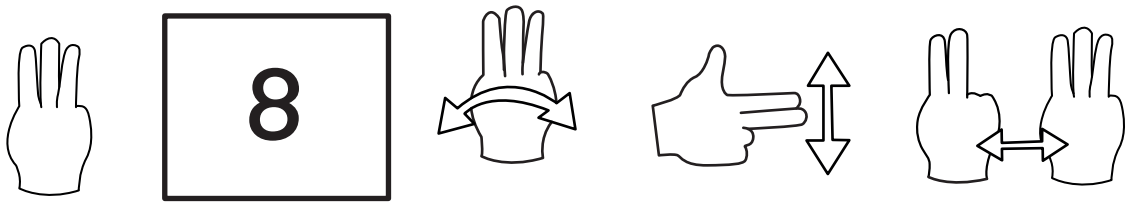

4. 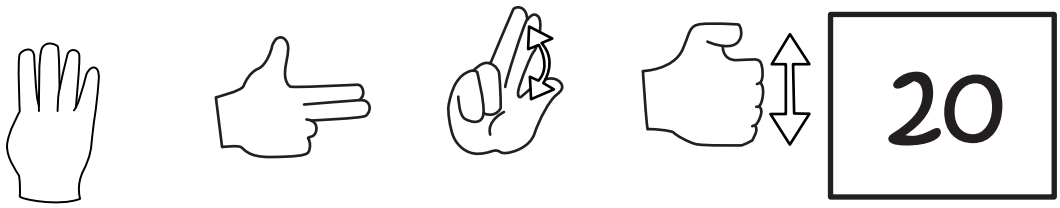

5. 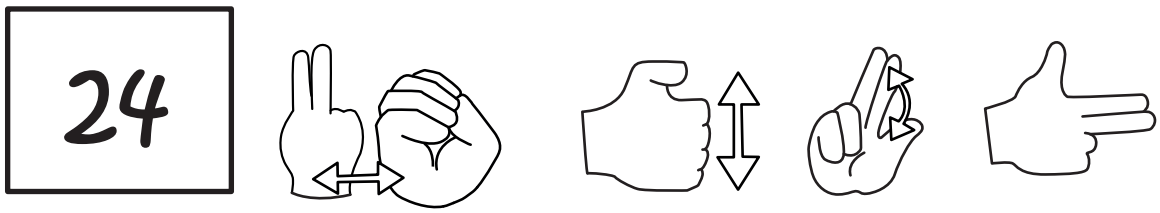

6. 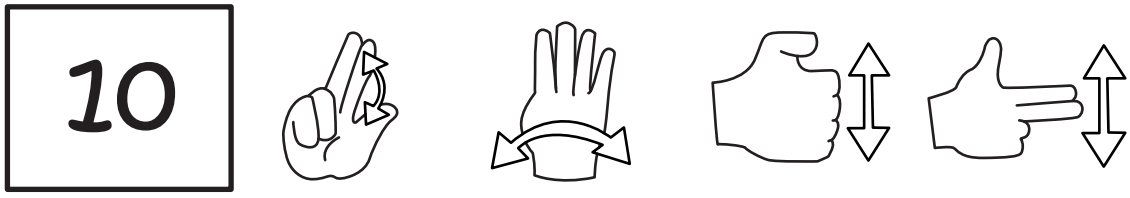

Copyright © 2012 Seen to be Heard™ (UK) Ltd. www.primarysign.com