Name:_____ Date: _____

Subtraction

Add the numbers that are signed below and write the answer in the answer box.

Question						Answer
1.	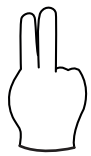	-	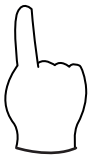	=		
2.	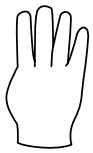	-	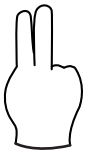	=		
3.	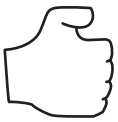	-	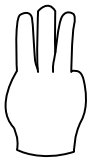	=		
4.	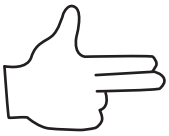	-	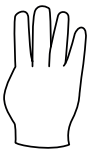	=		
5.	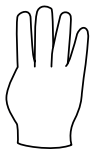	-	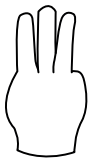	=		
6.	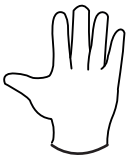	-	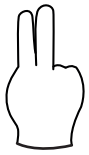	=		
7.	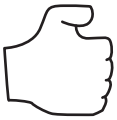	-	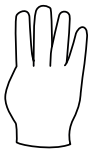	=		

Copyright © 2012 Seen to be Heard™ (UK) Ltd. www.primarysign.com

Name:_____ Date: _____

Subtraction

Add the numbers that are signed below and write the answer in the answer box.

Question						Answer
1.	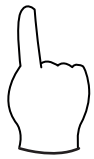	-	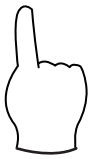	=		
2.	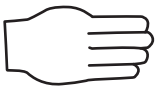	-	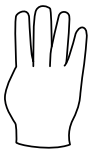	=		
3.	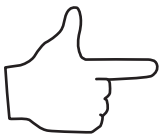	-	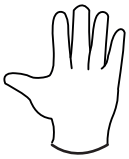	=		
4.	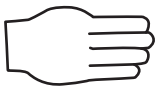	-	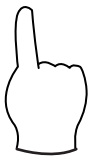	=		
5.	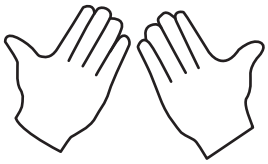	-	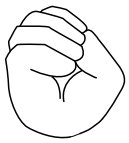	=		
6.	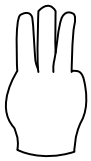	-	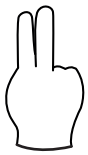	=		
7.	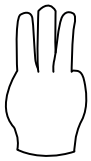	-	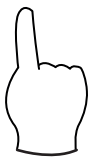	=		

Copyright © 2012 Seen to be Heard™ (UK) Ltd. www.primarysign.com

Name:_____ Date: _____

Subtraction

Add the numbers that are signed below and write the answer in the answer box.

Question					Answer
1.	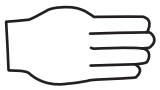	-	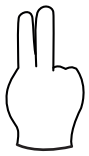	=	
2.	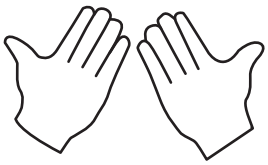	-	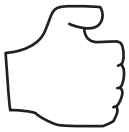	=	
3.	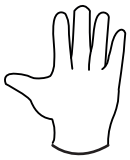	-	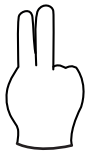	=	
4.	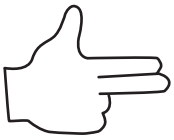	-	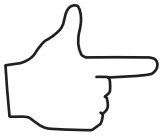	=	
5.	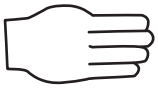	-	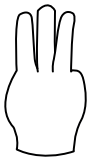	=	
6.	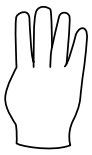	-	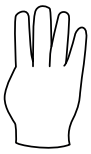	=	
7.	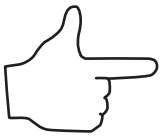	-	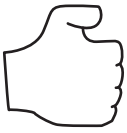	=	

Copyright © 2012 Seen to be Heard™ (UK) Ltd. www.primarysign.com

Name:_____ Date: _____

Subtraction

Add the numbers that are signed below and write the answer in the answer box.

Question **Answer**

1. 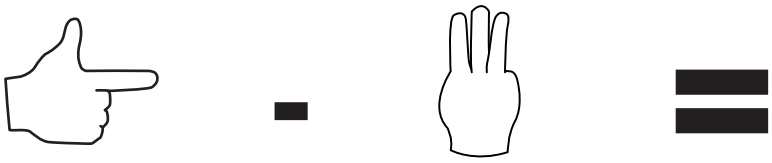 **=** _____

2. 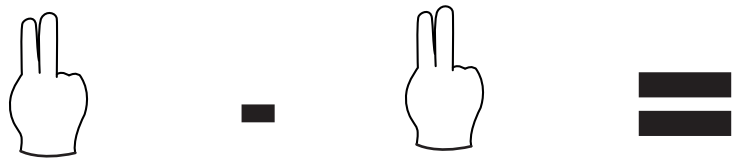 **=** _____

3. 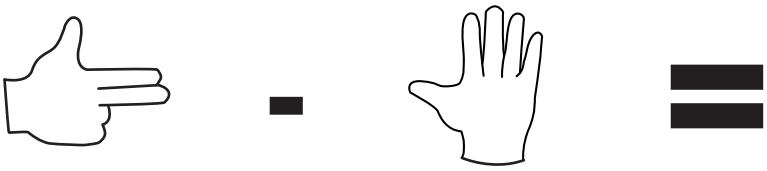 **=** _____

4. 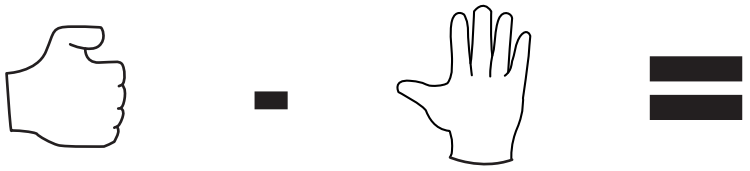 **=** _____

5. 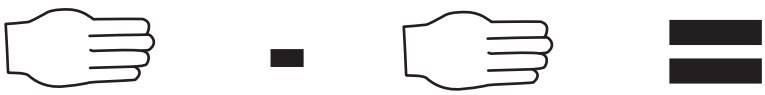 **=** _____

6. 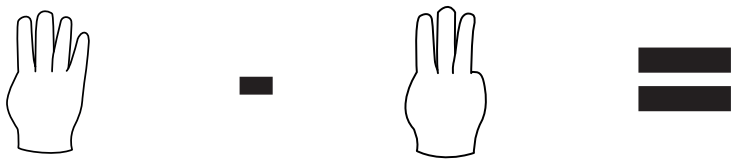 **=** _____

7. 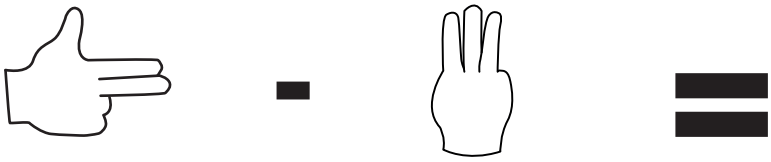 **=** _____

Copyright © 2012 Seen to be Heard™ (UK) Ltd. www.primarysign.com

Name:_____ Date: _____

Subtraction

Add the numbers that are signed below and write the answer in the answer box.

Question					Answer
1.	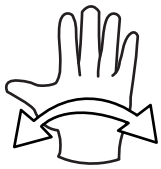	-	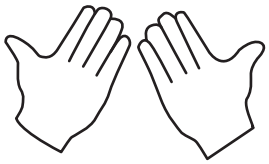	=	
2.	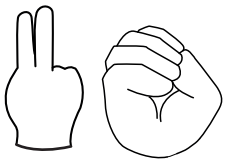	-	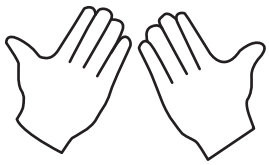	=	
3.	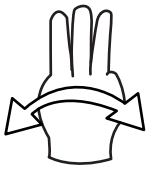	-	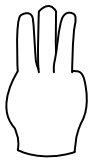	=	
4.	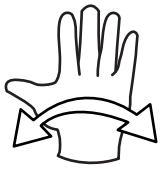	-	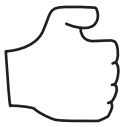	=	
5.	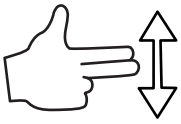	-	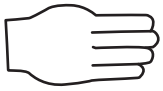	=	
6.	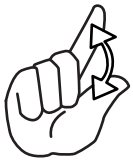	-	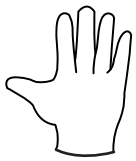	=	
7.	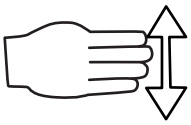	-	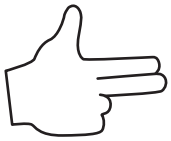	=	

Copyright © 2012 Seen to be Heard™ (UK) Ltd. www.primarysign.com

Name:_____ Date: _____

Subtraction

Add the numbers that are signed below and write the answer in the answer box.

Question					Answer
1.	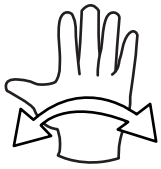	-	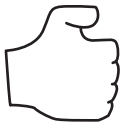	=	
2.	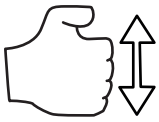	-	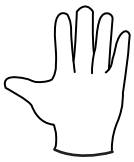	=	
3.	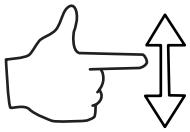	-	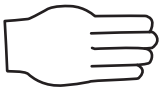	=	
4.	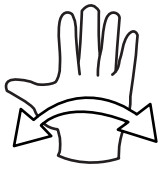	-	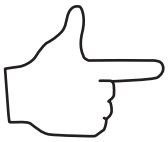	=	
5.	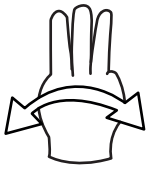	-	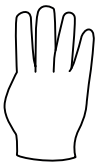	=	
6.	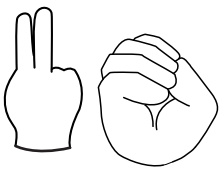	-	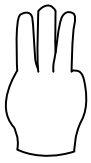	=	
7.	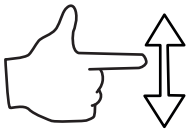	-	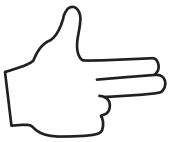	=	

Copyright © 2012 Seen to be Heard™ (UK) Ltd. www.primarysign.com

Name:_____ Date: _____

Subtraction

Add the numbers that are signed below and write the answer in the answer box.

Question Answer

1. 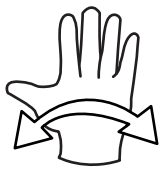 - 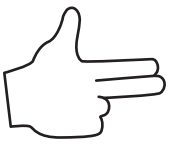 = _____

2. 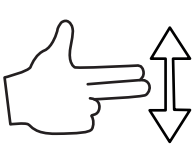 - 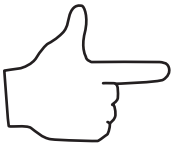 = _____

3. 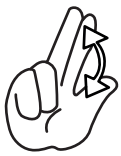 - 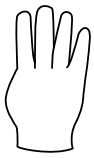 = _____

4. 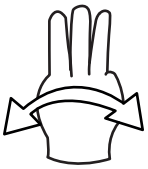 - 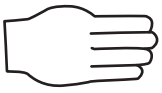 = _____

5. 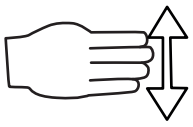 - 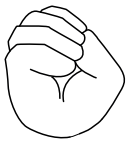 = _____

6. 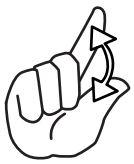 - 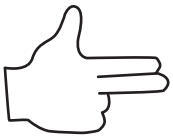 = _____

7. 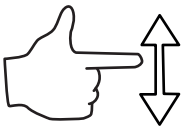 - 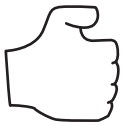 = _____

Copyright © 2012 Seen to be Heard™ (UK) Ltd. www.primarysign.com

Name:_____ Date: _____

Subtraction

Add the numbers that are signed below and write the answer in the answer box.

Question **Answer**

1. 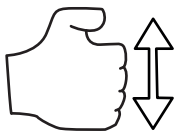 - 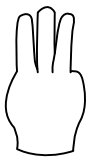 = _____

2. 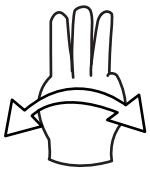 - 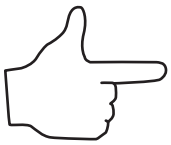 = _____

3. 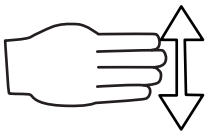 - 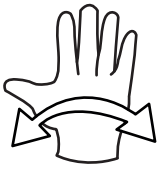 = _____

4. 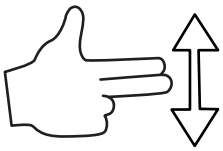 - 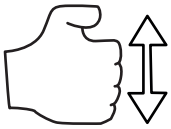 = _____

5. 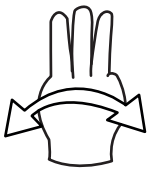 - 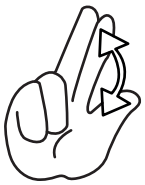 = _____

6. 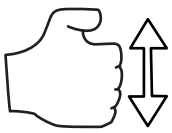 - 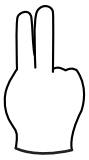 = _____

7. 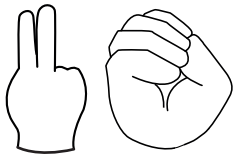 - 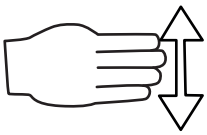 = _____

Copyright © 2012 Seen to be Heard™ (UK) Ltd. www.primarysign.com